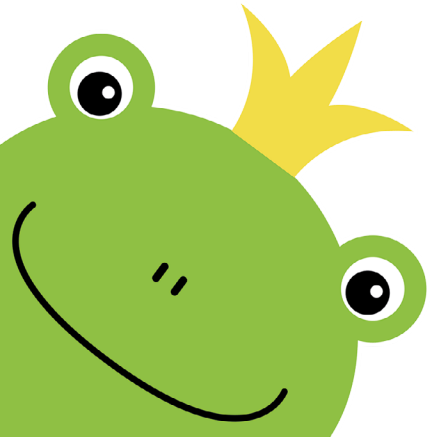

Frosch • Punkt • Vier
Rechnen lernen mit der Kraft der kleinen Zahl

Die Arbeitsblätter

Hat ein Kind mit Hilfe des Materials den inhaltlichen Zugang zu den Rechenschritten gefunden, ist der Zeitpunkt erreicht, Arbeitsblätter zur Verfügung zu stellen. Diese kann es mit Begleitung oder allein bearbeiten. Auch hier haben wir ein Paket geschnürt, um Ihnen die Arbeit zu erleichtern.

In dieser Sammlung finden Sie ein Arbeitsblatt zur Gestaltung, in das Sie eigene Aufgabenstellungen direkt am Rechner eintragen können. Des Weiteren finden Sie fertig gestaltete Blätter zu den Themenbereichen **Mengen, Additions-** und **Subtraktionsaufgaben.** Bei den Mengen geht es um verschiedene Darstellungsweisen, bei den Additions- und Subtraktionsaufgaben zusätzlich um die Lösung der Aufgaben. Alle Schritte werden in drei Stufen (I - III) erarbeitet und für jede Stufe stehen drei verschiedene Arbeitsblätter zur Verfügung (a-c).

Im Kopfbereich der Arbeitsblätter gibt ein Frosch in einer Sprechblase eine Arbeitsanleitung als Text und mit Symbolen. Im Arbeitsbereich finden sich die vertrauten Viererfelder, die dann mit Plättchen, Punkten oder/und Zahlen bearbeitet werden.

Die Arbeitsblätter sind farbig gestaltet, da die blau-rot-Unterscheidbarkeit bei Graustufen problematisch ist. Um Tinte - und damit Kosten - beim Ausdrucken zu sparen, achten Sie darauf, die Druckqualität in den Einstellungen Ihres Druckers zu verringern.

Inhalt

(Gewünschtes anklicken)

Das Arbeitsblatt für die eigene Gestaltung Blatt 1

Mengen darstellen Blatt 2

Additionsaufgaben darstellen Blatt 11

Additionsaufgaben lösen Blatt 20

Subtraktionsaufgaben darstellen Blatt 29

Subtraktionsaufgaben lösen Blatt 38

www.Frosch-Punkt-Vier.de
Konzept und Copyright: Dr. Angela Musan-Berning
Design und Layout: wegner-web-design.de - Hilke Wegner
Version 1.0
Wentorf und Mölln 2024

Im Rahmen der Arbeit mit dem Förderprogramm dürfen Sie sämtliche Arbeitsblätter frei nutzen, die Verbreitung ist nicht gestattet.
Das Arbeitsmaterial unterliegt dem Copyright.

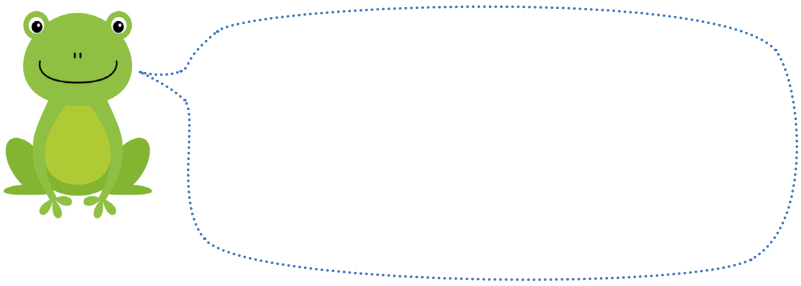

Name _____

Datum _____

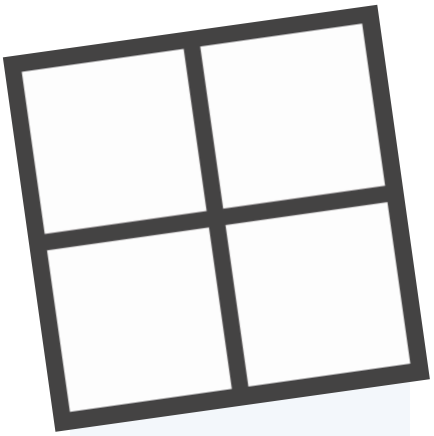

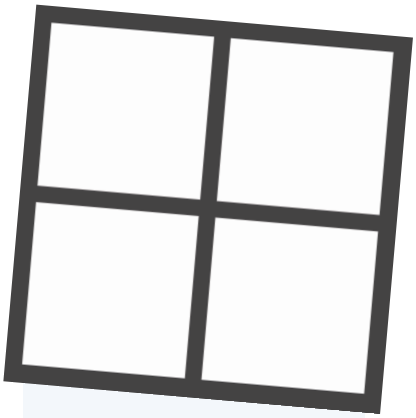

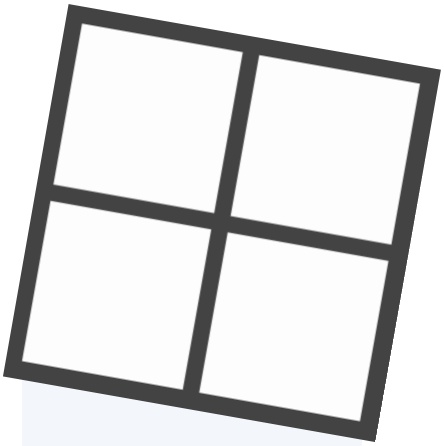

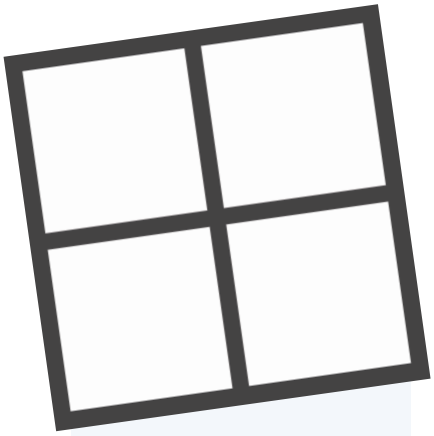

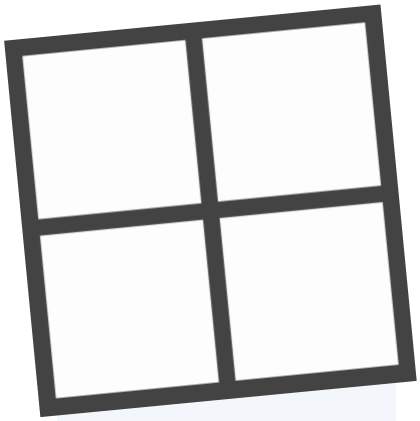

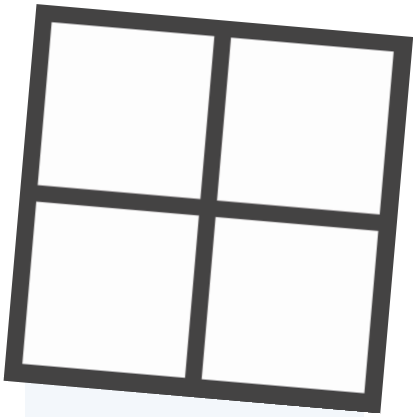

© A. Musan-Berning

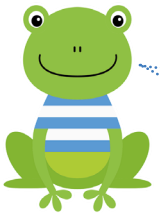

Lege mit Plättchen.

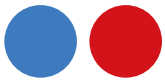

Name _____

Datum _____

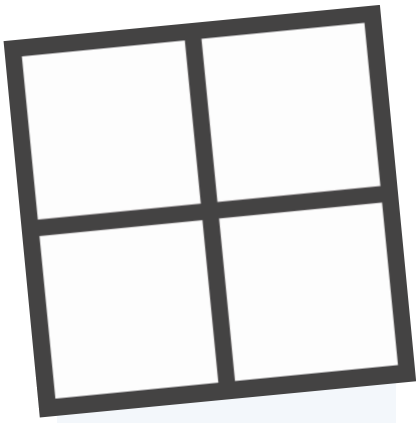

2

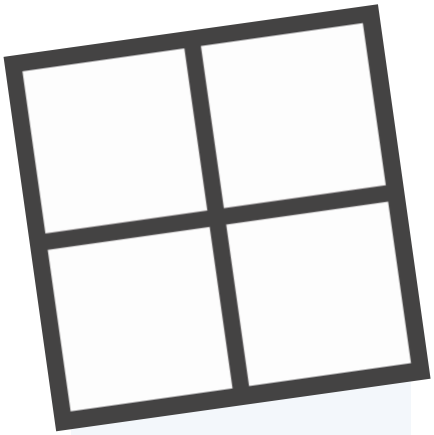

1

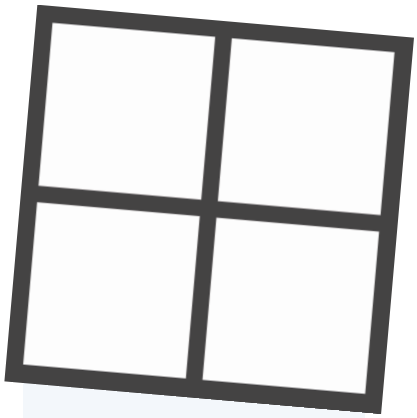

3

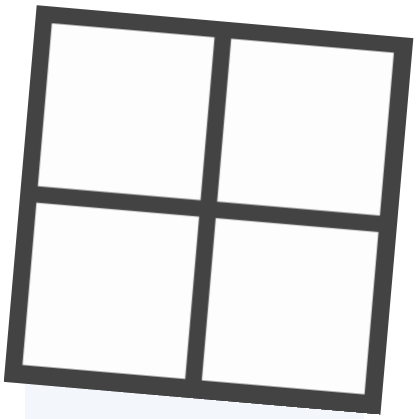

0

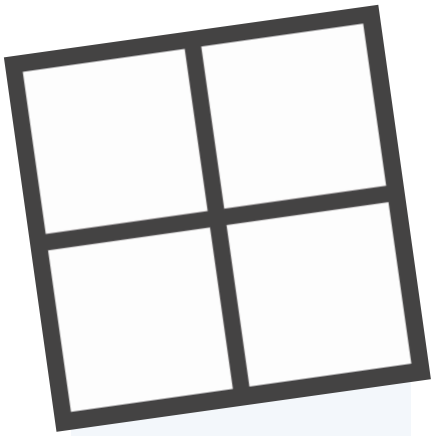

4

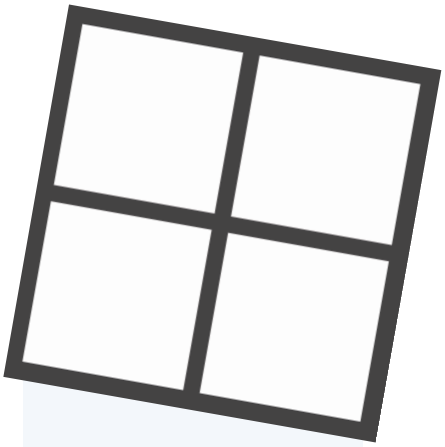

2

© A. Musan-Berning

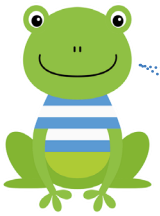

Lege mit Plättchen.

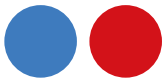

Name _____

Datum _____

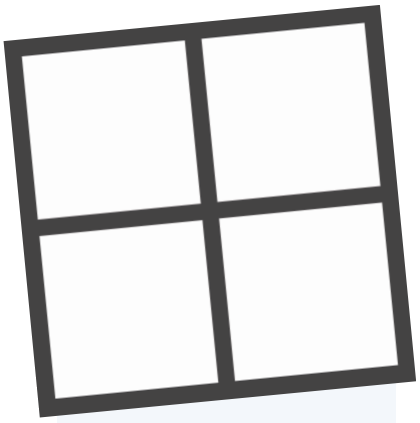

3

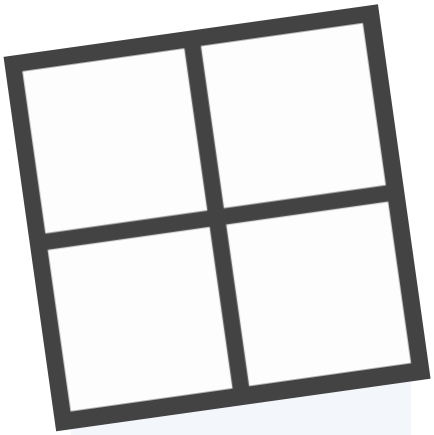

0

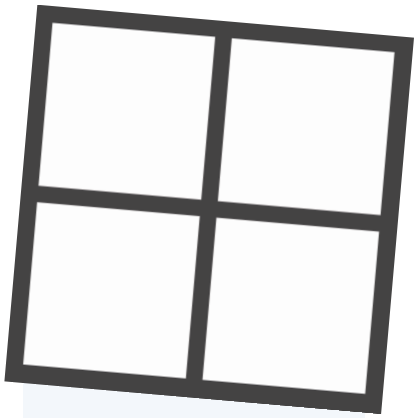

1

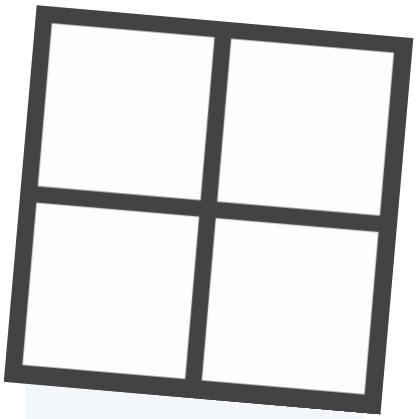

4

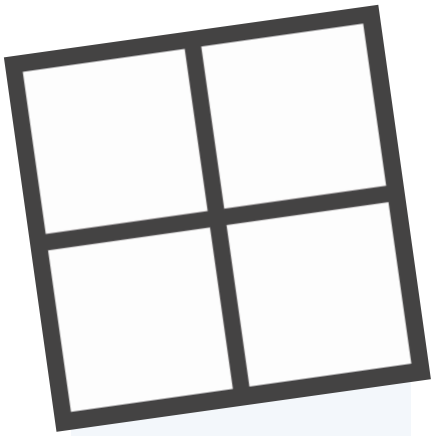

2

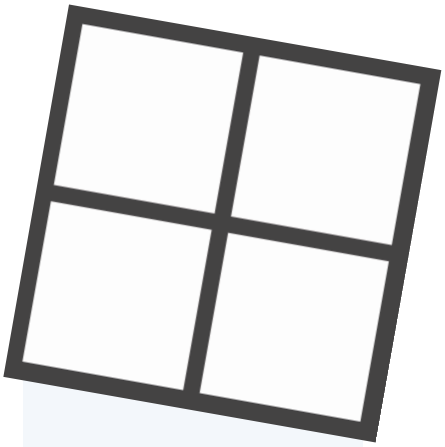

3

© A. Musan-Berning

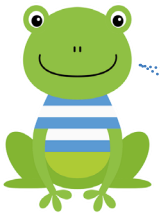

Lege mit Plättchen.

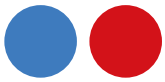

Name _____

Datum _____

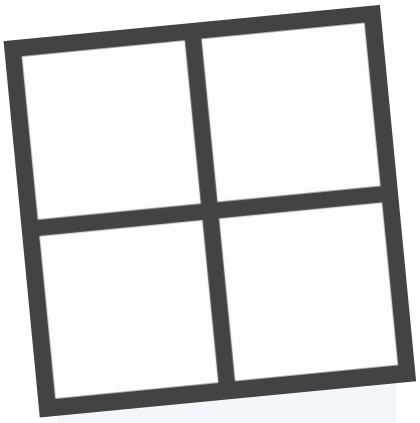

4

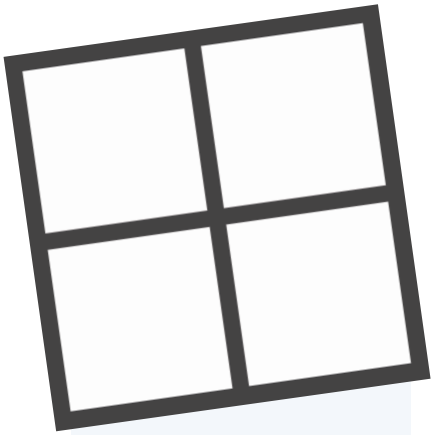

2

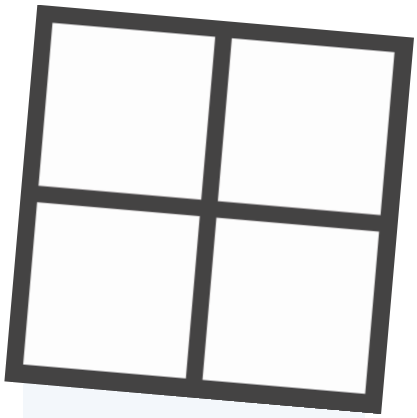

1

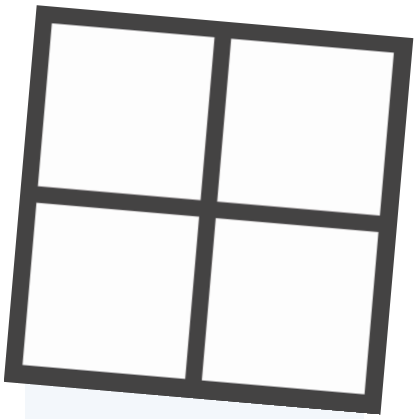

3

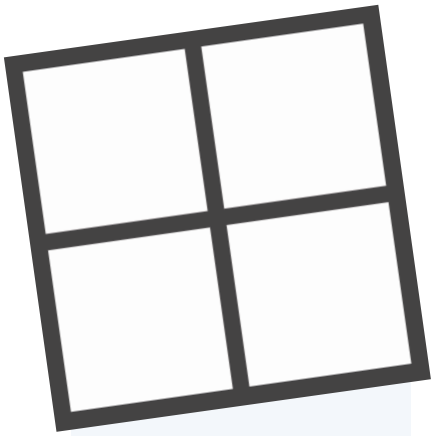

0

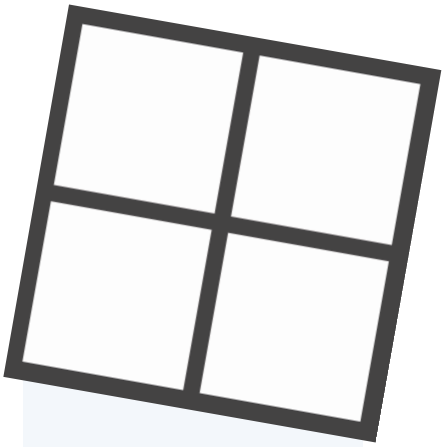

1

© A. Musan-Berning

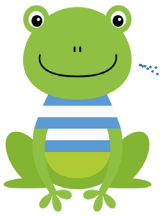

Male Punkte.

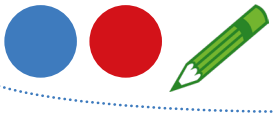

Name _____

Datum _____

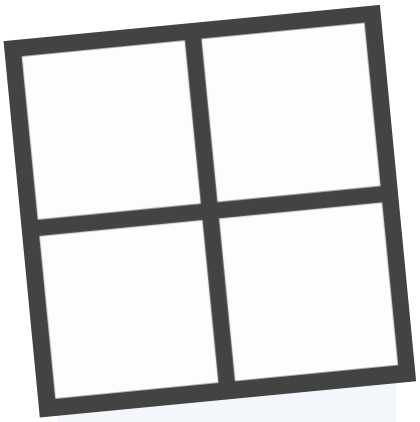

1

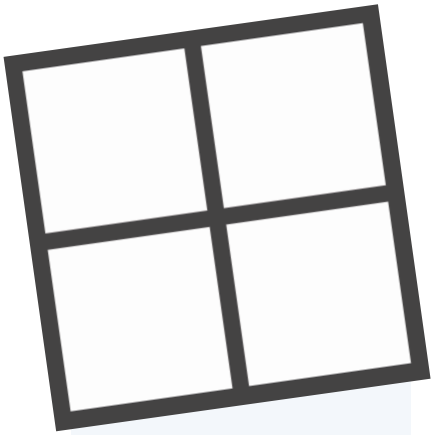

3

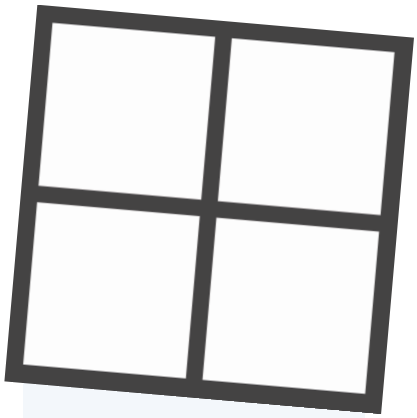

0

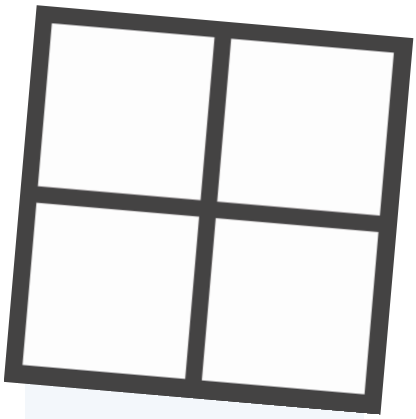

2

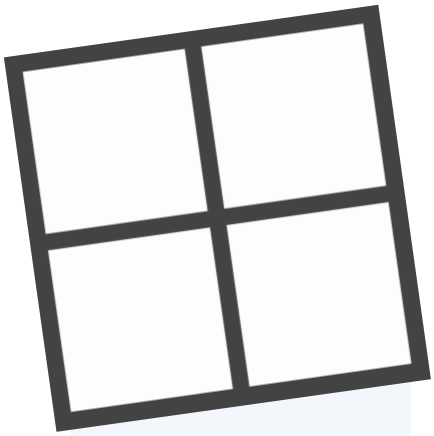

4

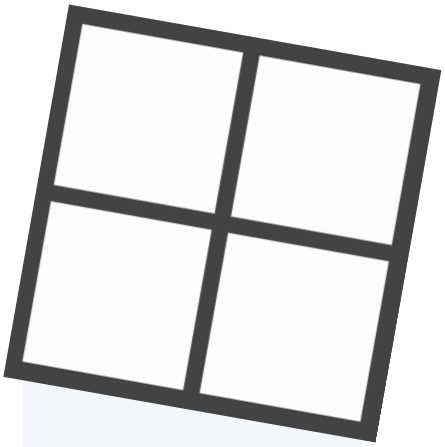

3

© A. Musan-Berning

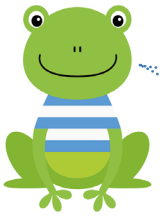

Male Punkte.

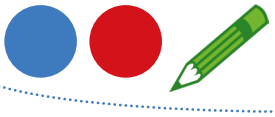

Name _____

Datum _____

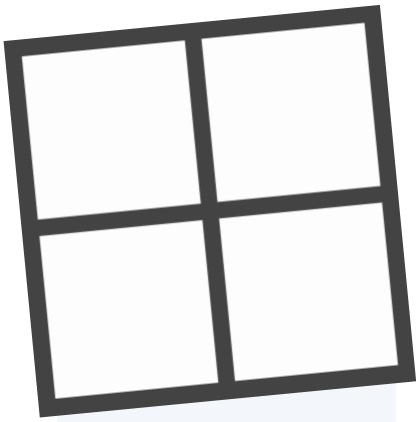

2

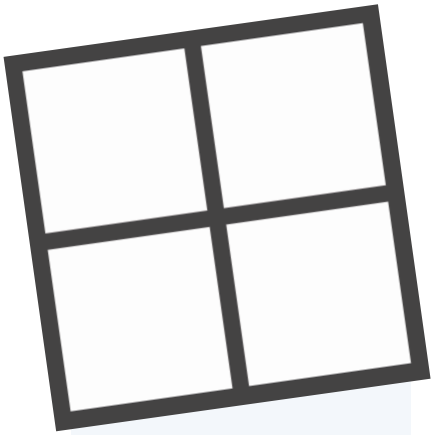

0

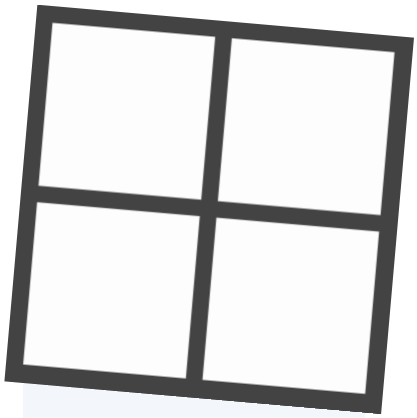

3

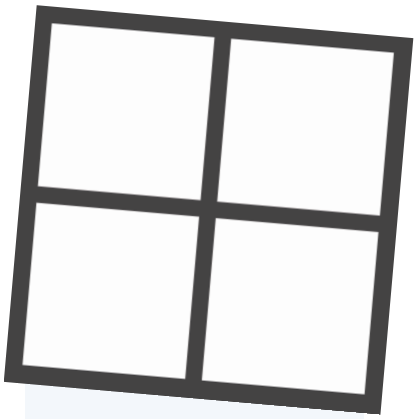

4

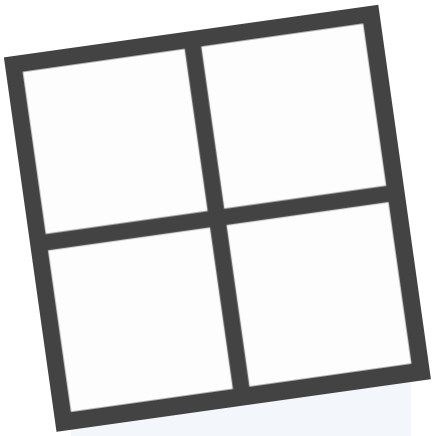

2

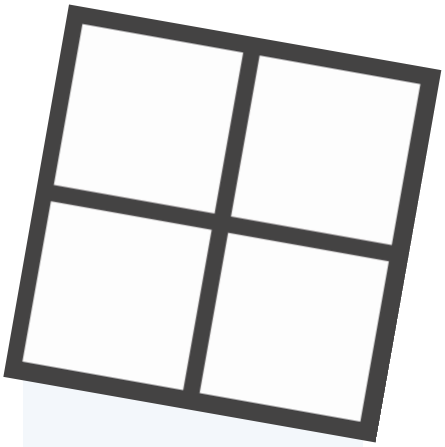

1

© A. Musan-Berning

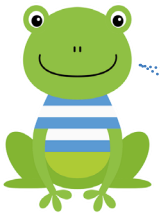

Male Punkte.

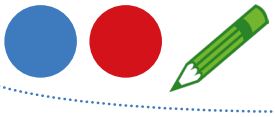

Name _____

Datum _____

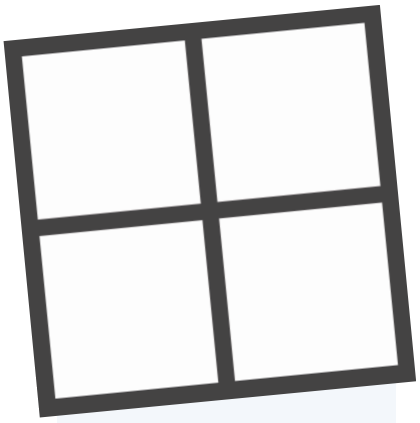

3

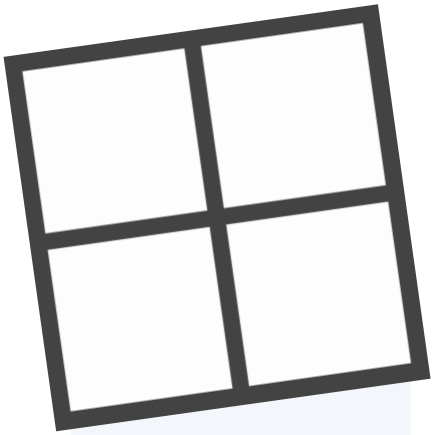

4

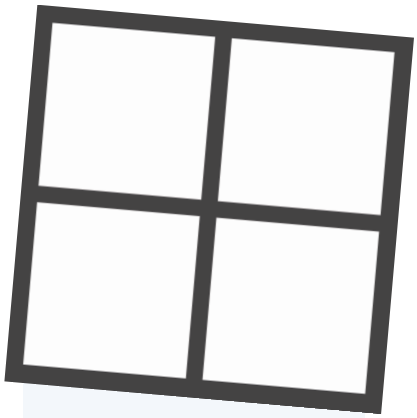

1

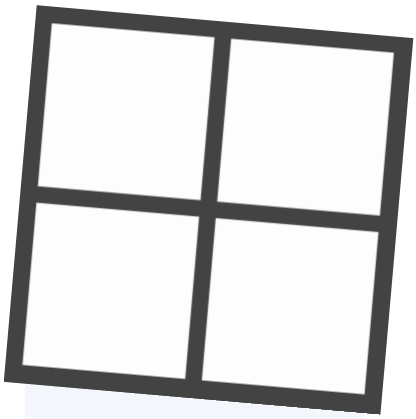

2

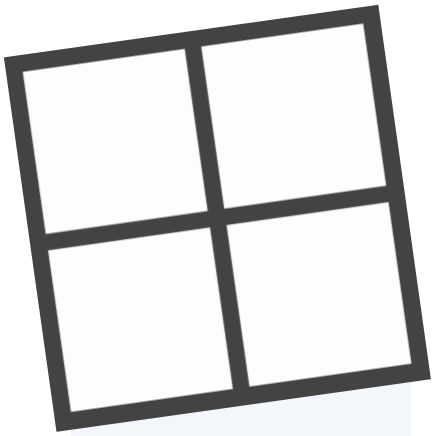

0

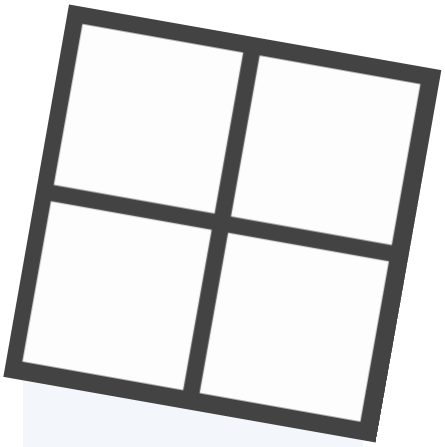

1

© A. Musan-Berning

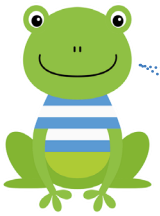

Schreibe die Zahl.

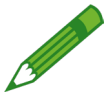

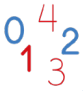

Name _____

Datum _____

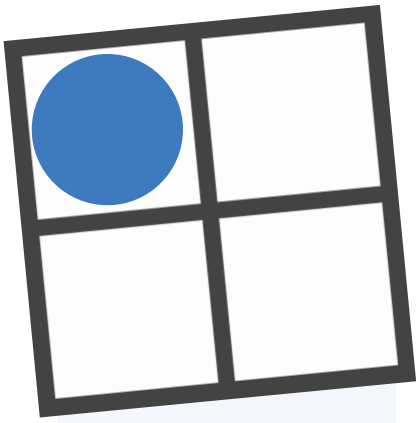

_____

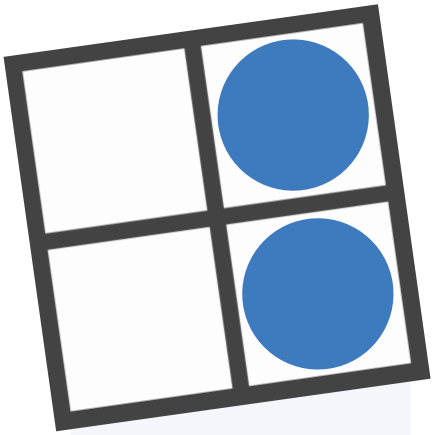

_____

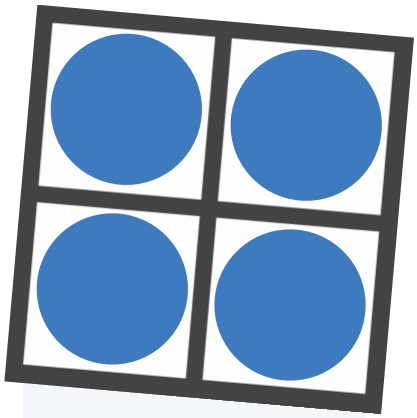

_____

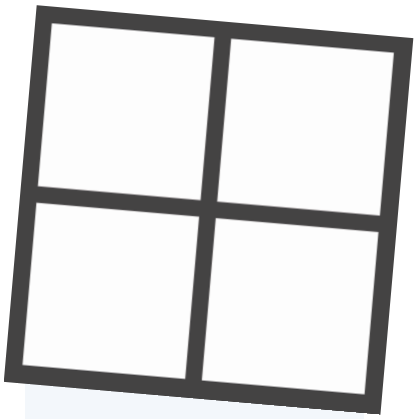

_____

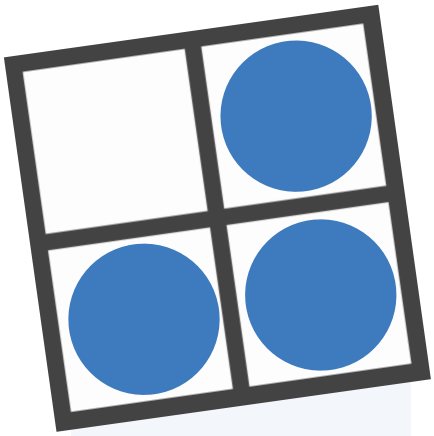

_____

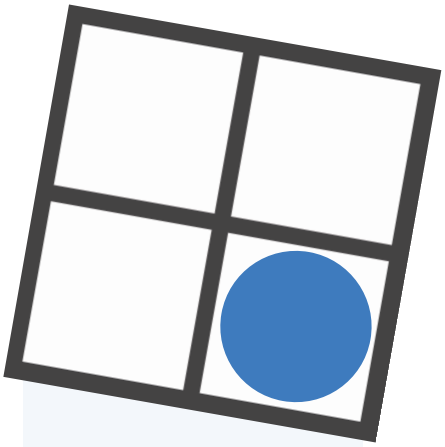

_____

© A. Musan-Berning

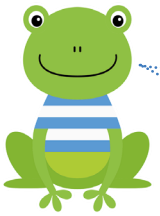

Schreibe die Zahl.

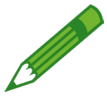

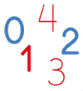

Name _____

Datum _____

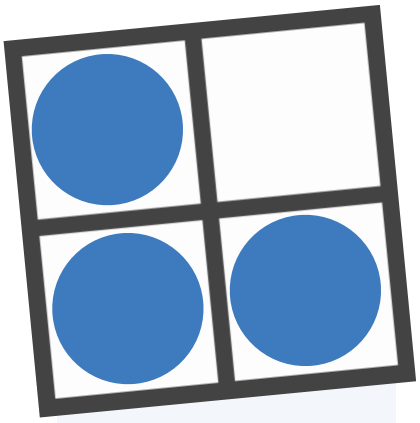

_____

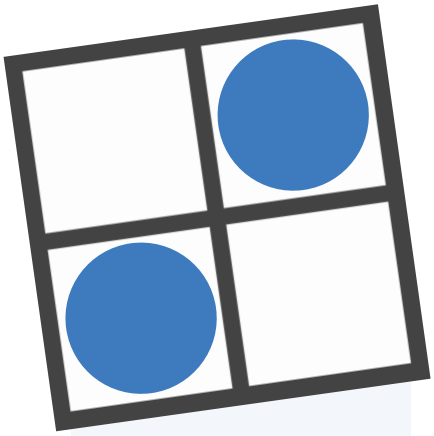

_____

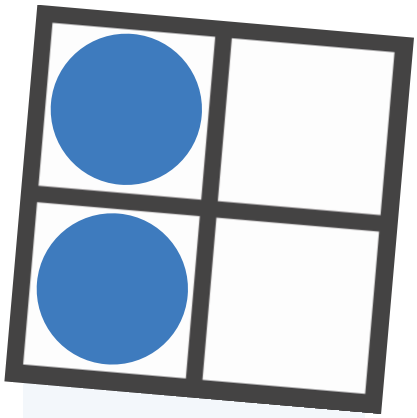

_____

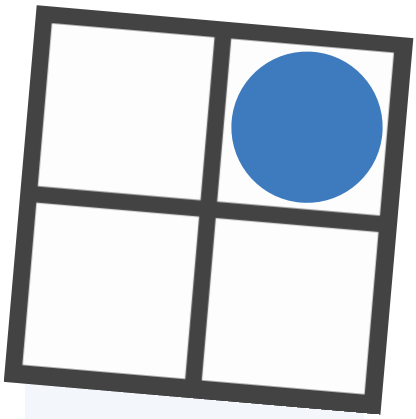

_____

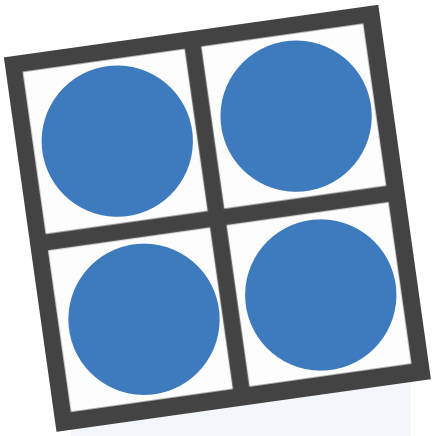

_____

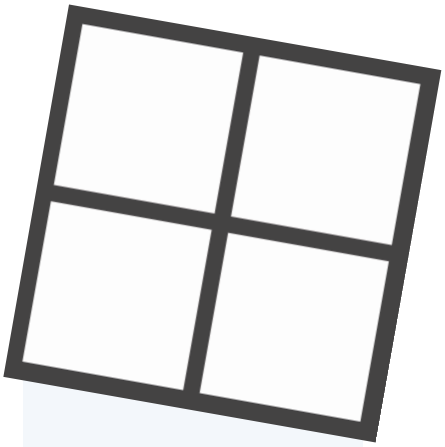

_____

© A. Musan-Berning

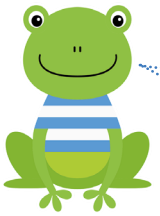

Schreibe die Zahl.

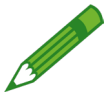

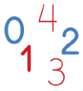

Name _____

Datum _____

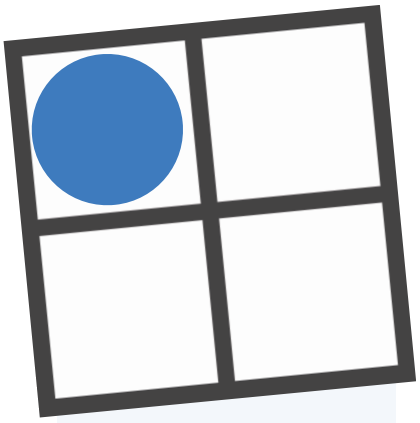

_____

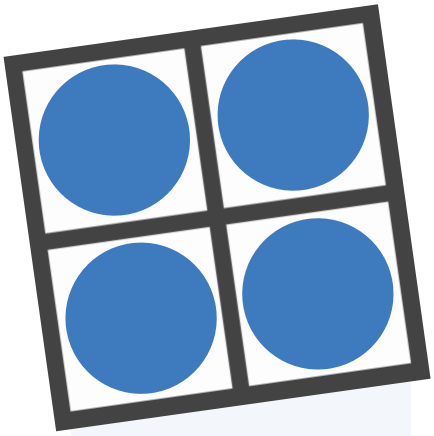

_____

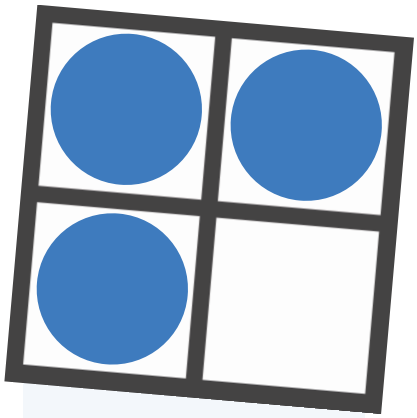

_____

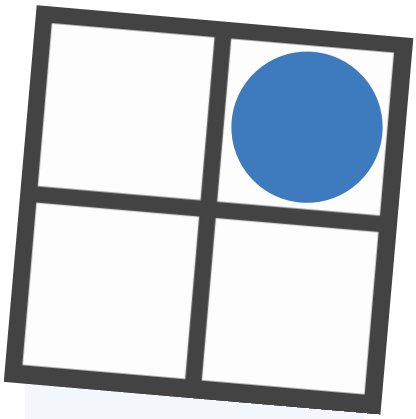

_____

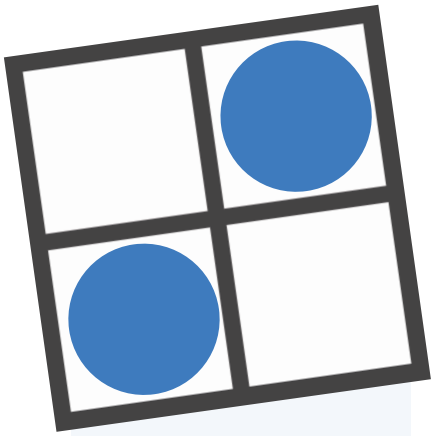

_____

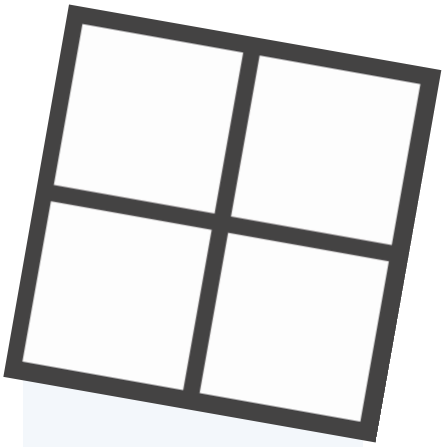

_____

© A. Musan-Berning

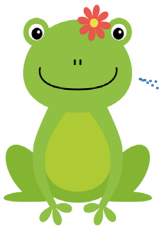

Lege mit blauen und roten Plättchen.

Name _____

Datum _____

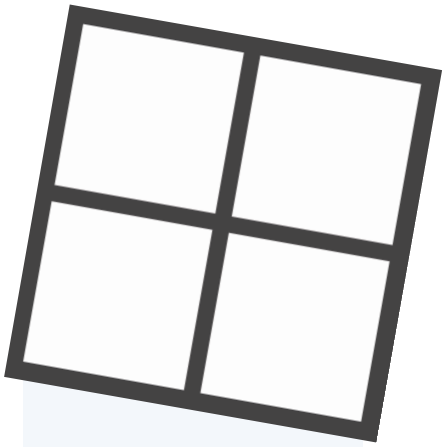

1 + 1

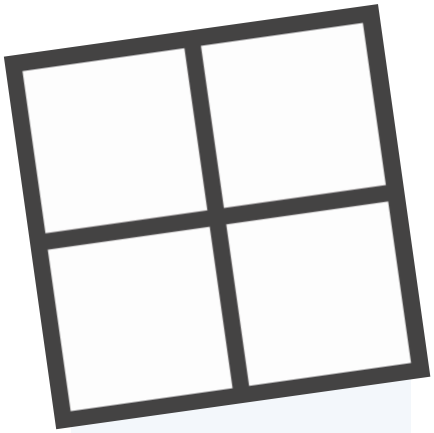

2 + 1

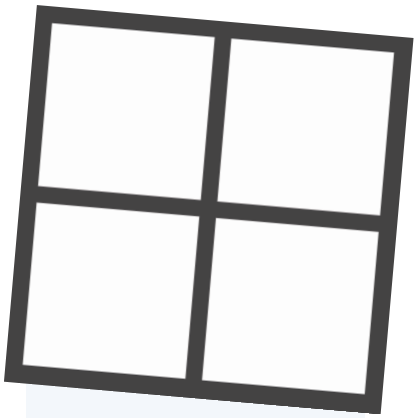

2 + 2

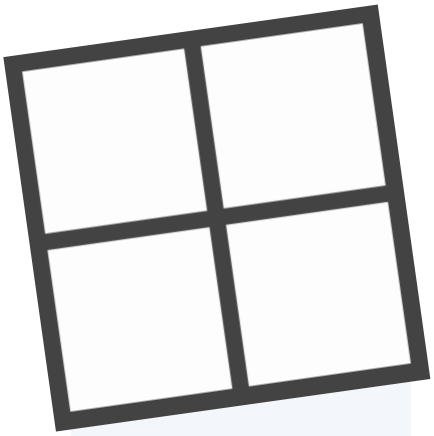

3 + 1

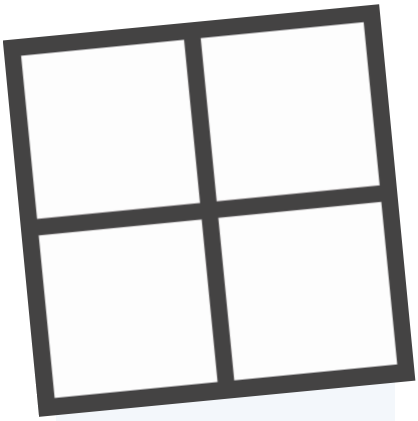

1 + 2

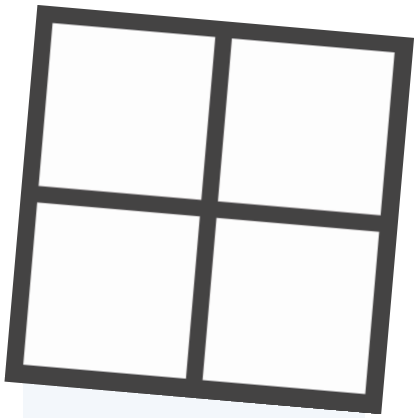

1 + 3

© A. Musan-Berning

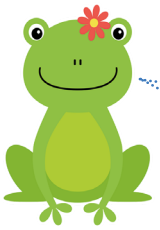

Lege mit blauen und roten Plättchen.

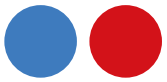

Name _____

Datum _____

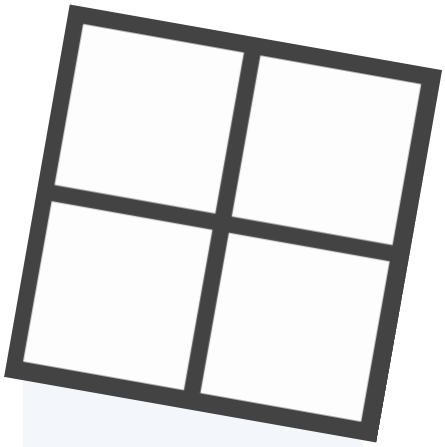

2+1 _____

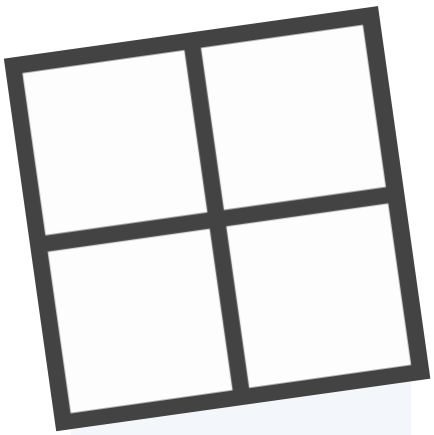

1+3 _____

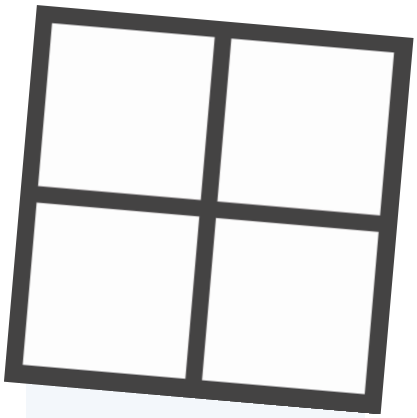

1+1 _____

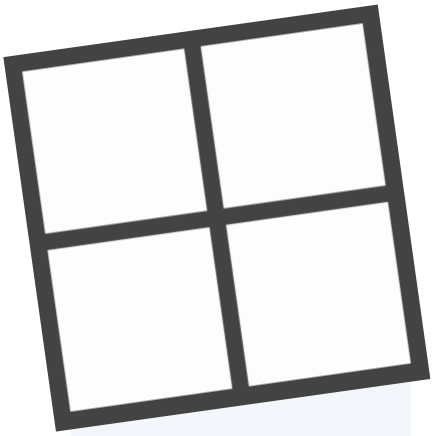

2+0 _____

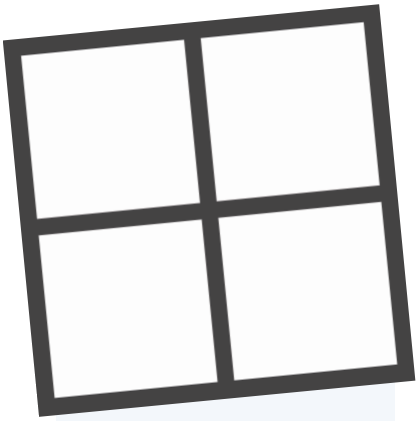

2+2 _____

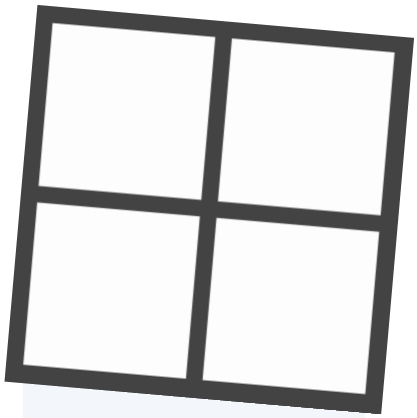

1+2 _____

© A. Musan-Berning

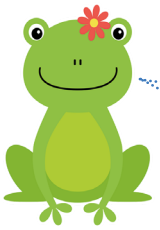

Lege mit blauen und roten Plättchen.

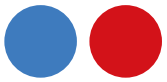

Name _____

Datum _____

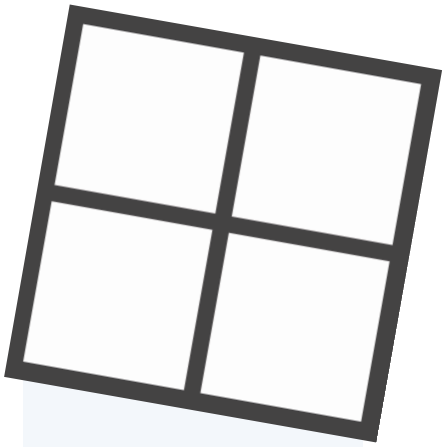

3 + 1

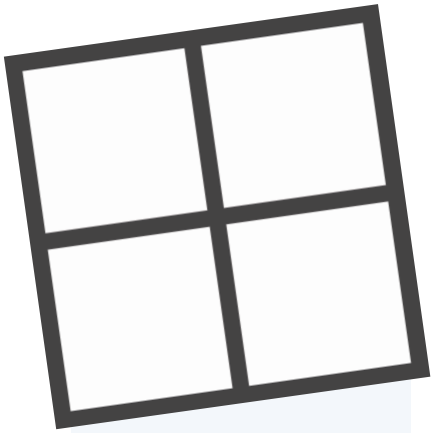

4 + 0

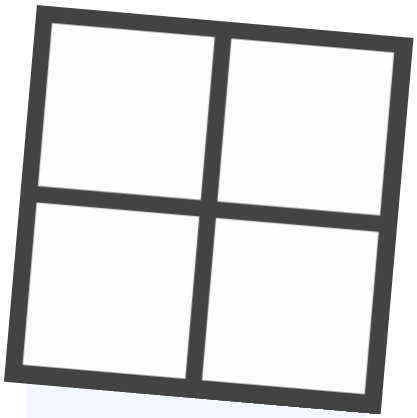

1 + 2

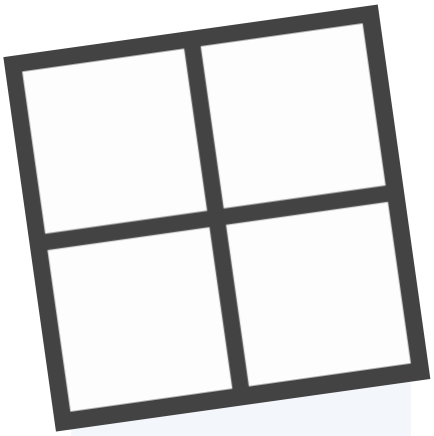

2 + 1

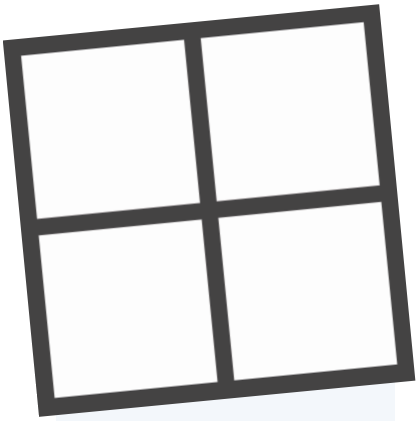

2 + 2

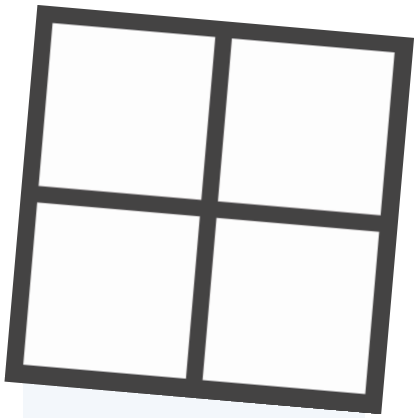

0 + 3

© A. Musan-Berning

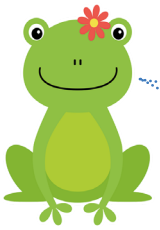

Male blaue und rote Punkte.

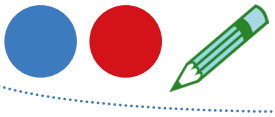

Name _____

Datum _____

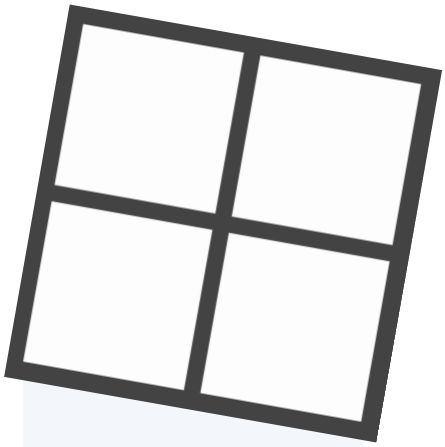

2+1

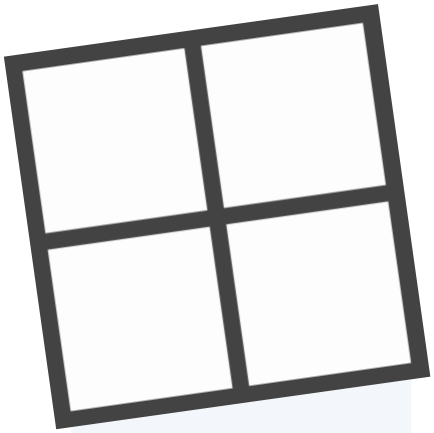

1+1

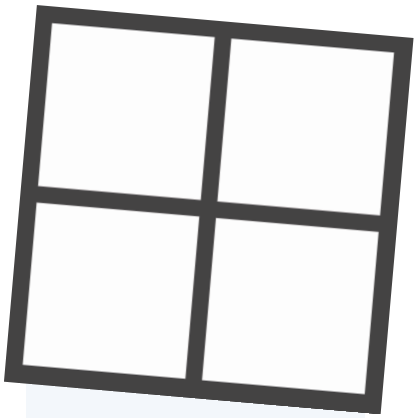

2+2

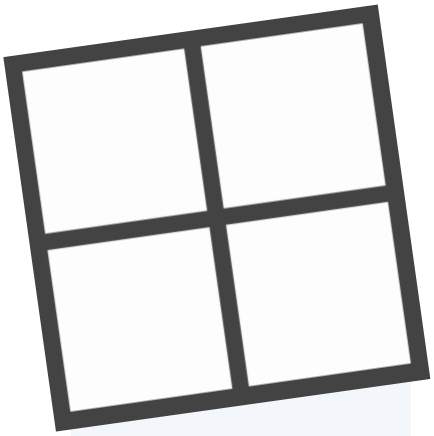

1+3

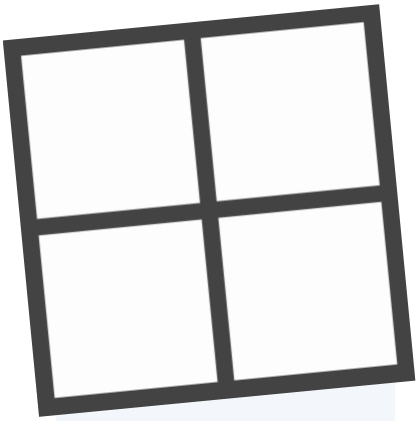

4+0

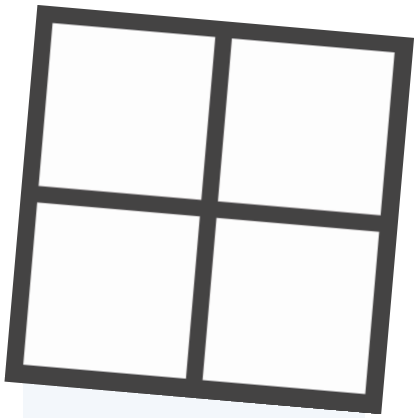

3+1

© A. Musan-Berning

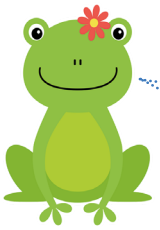

Male blaue und rote Punkte.

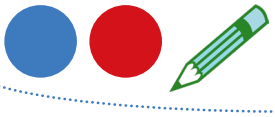

Name _____

Datum _____

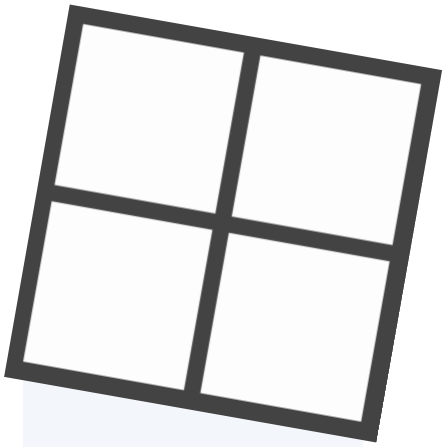

2+2

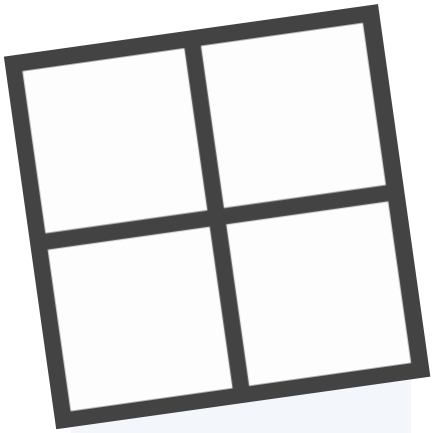

1+3

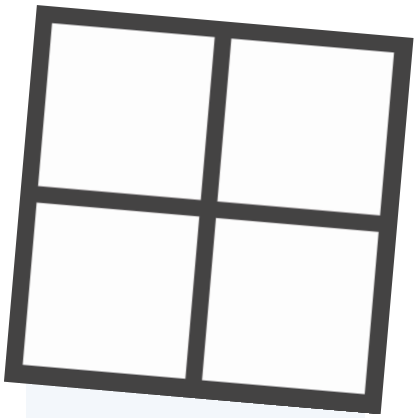

2+0

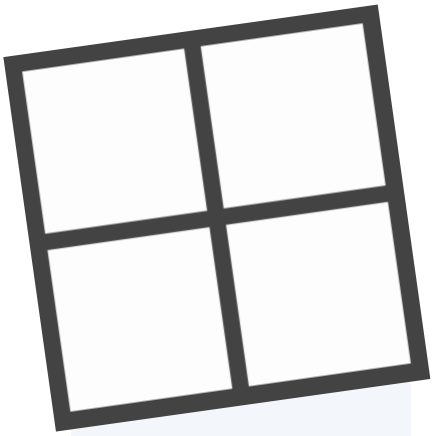

4+0

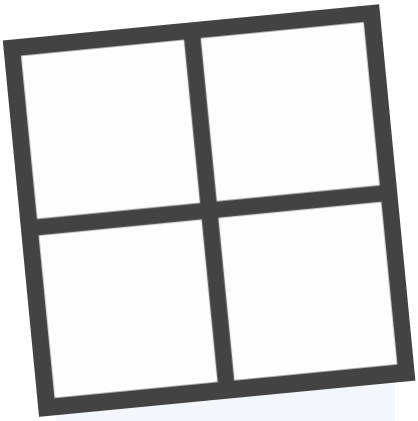

2+1

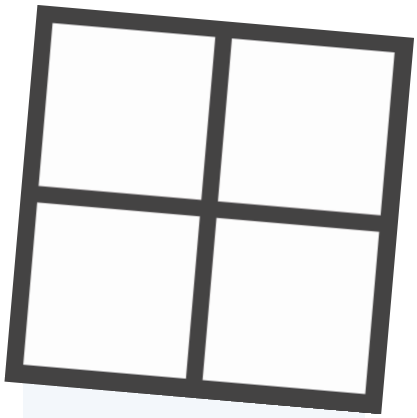

3+1

© A. Musan-Berning

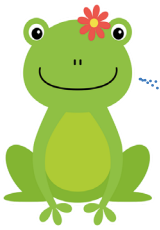

Male blaue und rote Punkte.

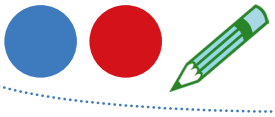

Name _____

Datum _____

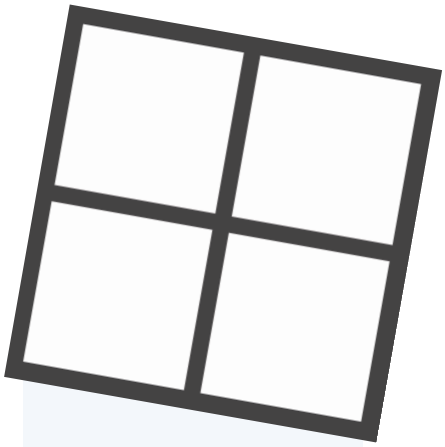

3 + 1

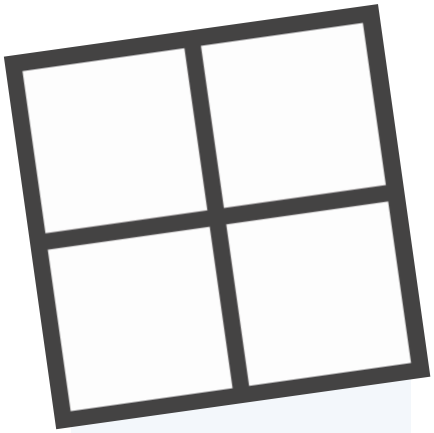

3 + 0

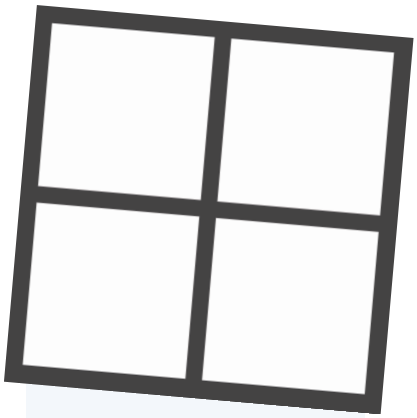

1 + 2

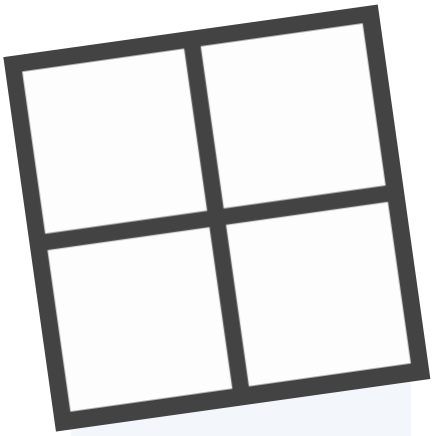

0 + 4

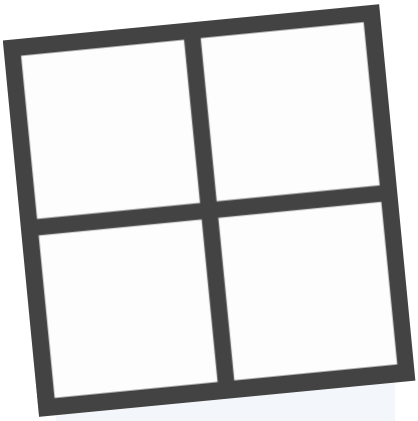

2 + 0

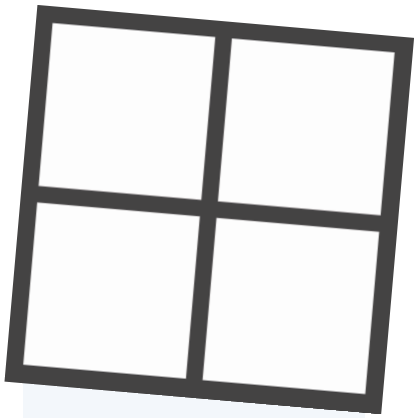

2 + 2

© A. Musan-Berning

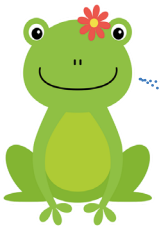

Schreibe die Aufgabe.

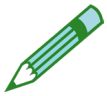

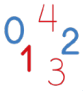

Name .....

Datum .....

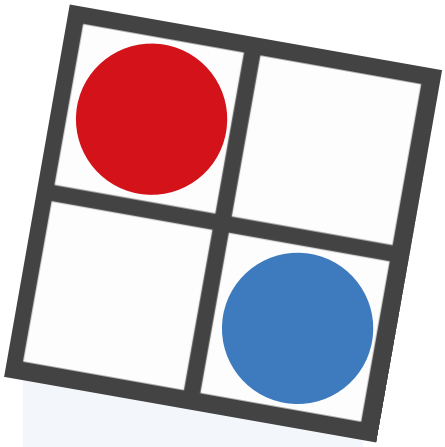

.....

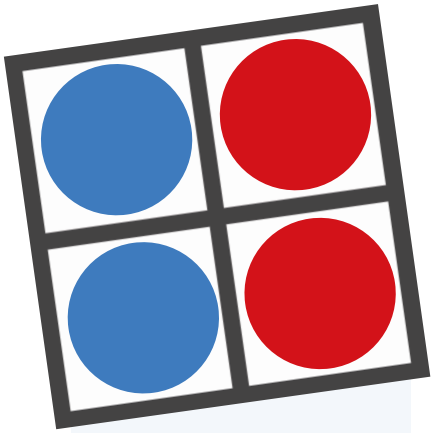

.....

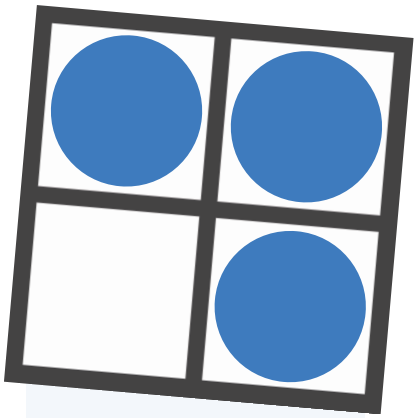

.....

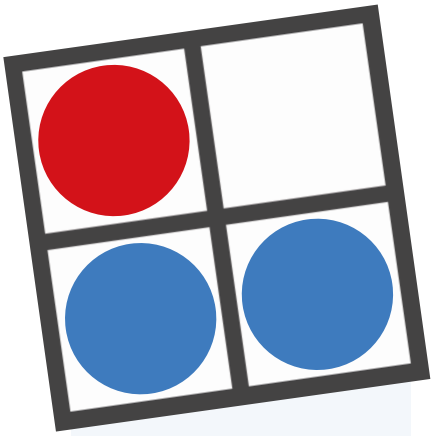

.....

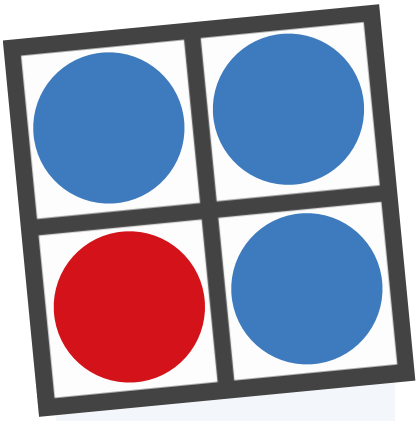

.....

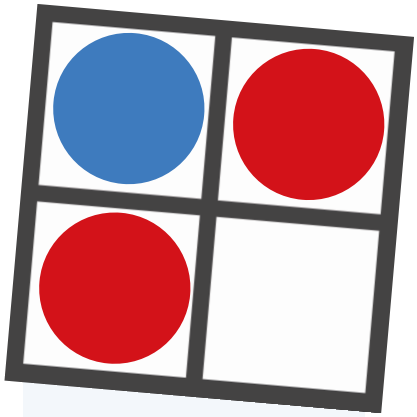

.....

© A. Musan-Berning

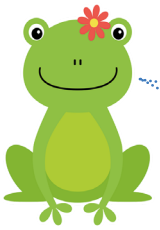

Schreibe die Aufgabe.

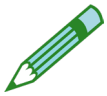

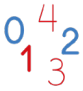

Name .....

Datum .....

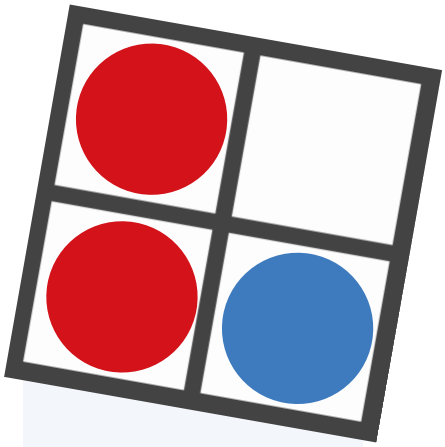

.....

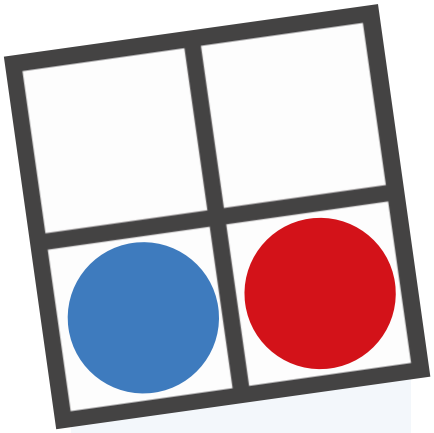

.....

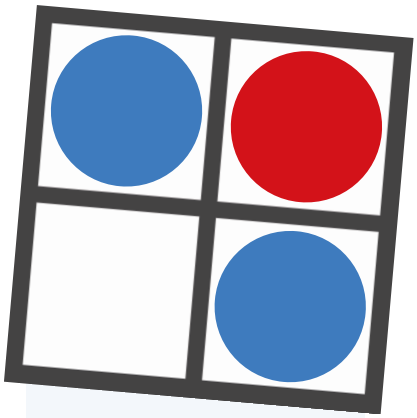

.....

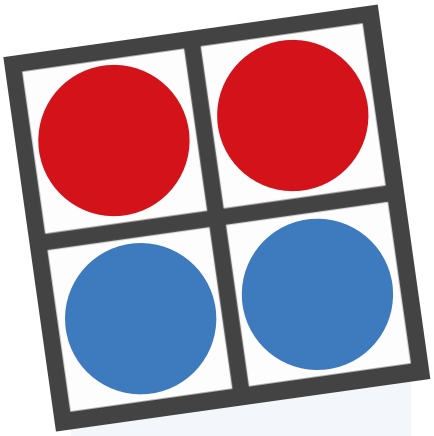

.....

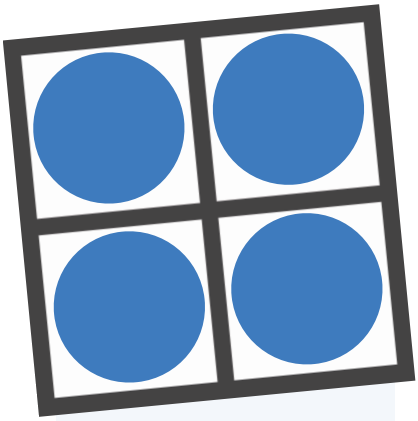

.....

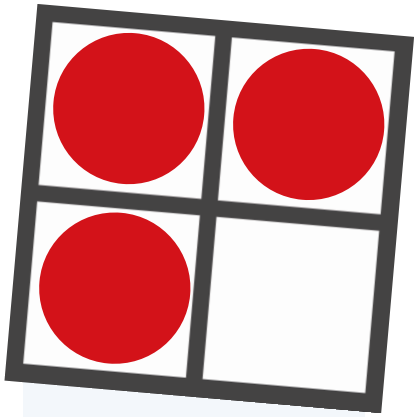

.....

© A. Musan-Berning

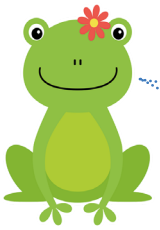

Schreibe die Aufgabe.

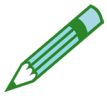

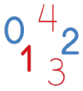

Name .....

Datum .....

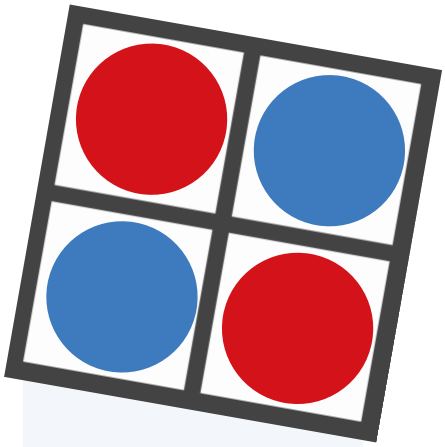

.....

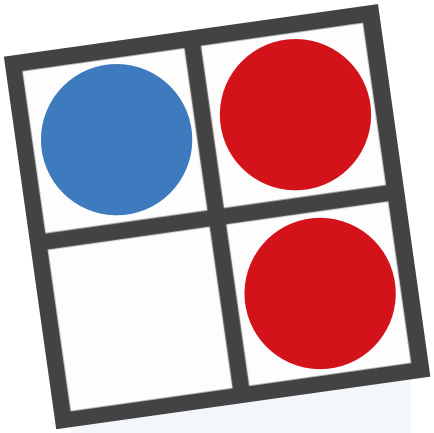

.....

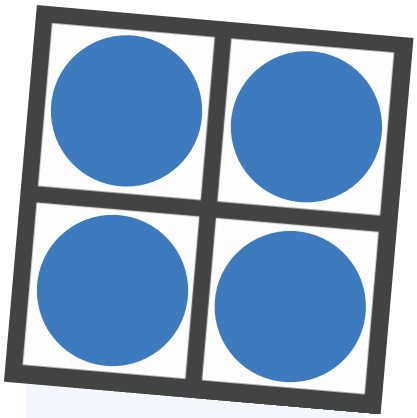

.....

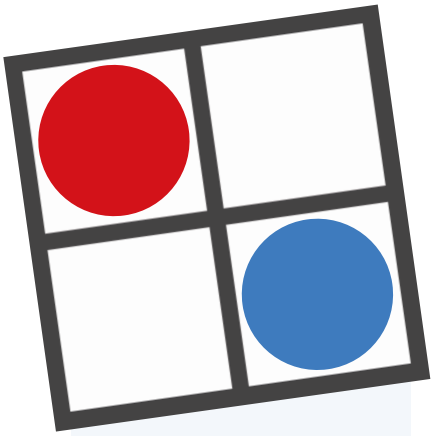

.....

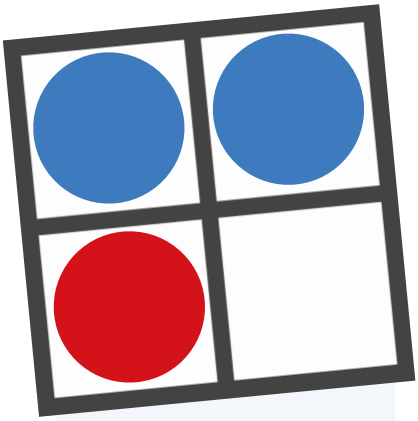

.....

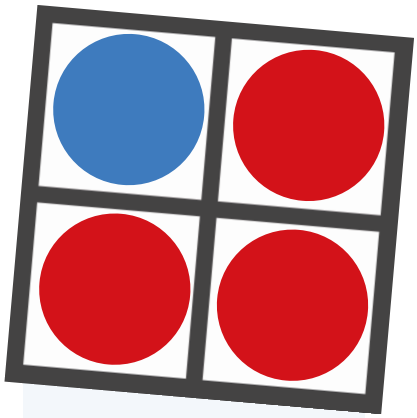

.....

© A. Musan-Berning

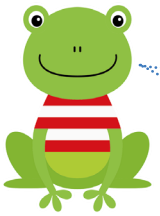

Lege mit Plättchen und sage die Aufgabe. Schreibe das Ergebnis auf.

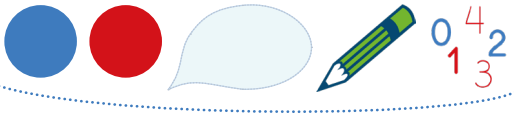

Name _____

Datum _____

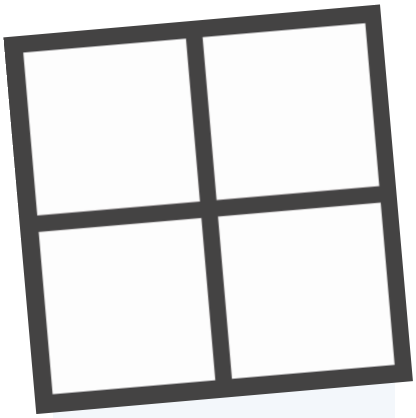

2 + 1 = ___

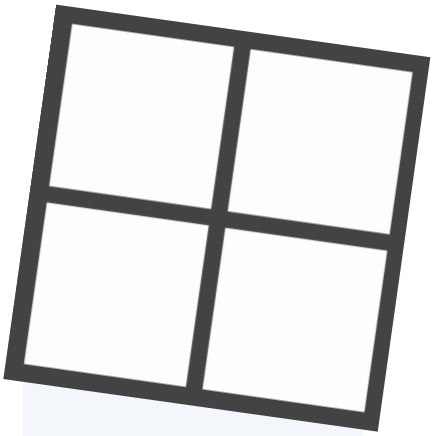

1 + 1 = ___

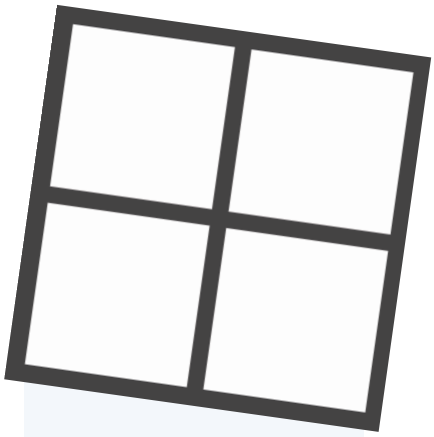

2 + 2 = ___

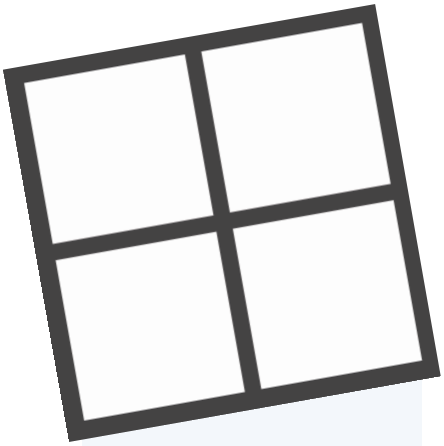

1 + 3 = ___

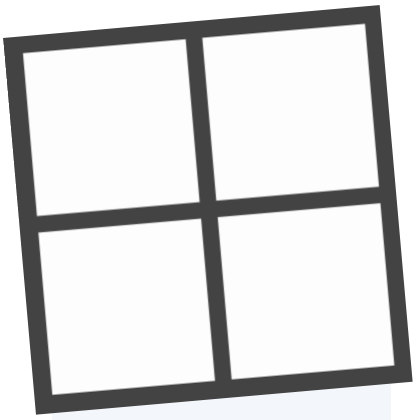

4 + 0 = ___

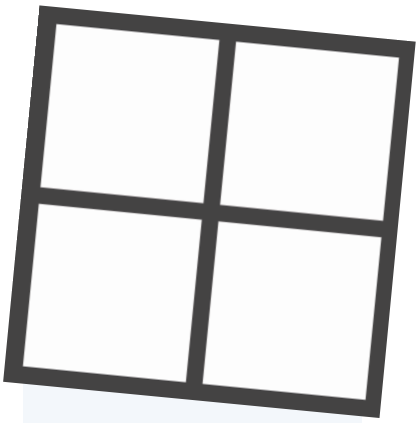

3 + 1 = ___

© A. Musan-Berning

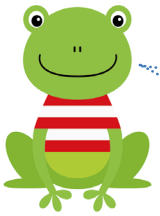

Lege mit Plättchen und sage die Aufgabe. Schreibe das Ergebnis auf.

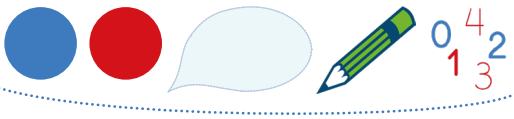

Name _____

Datum _____

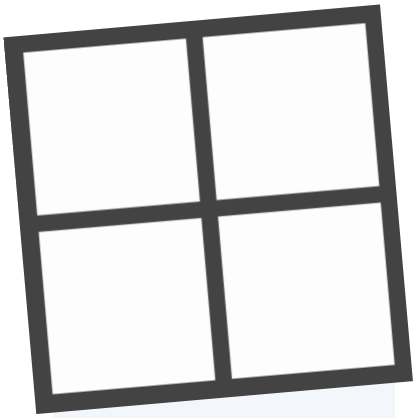

1 + 2 = ___

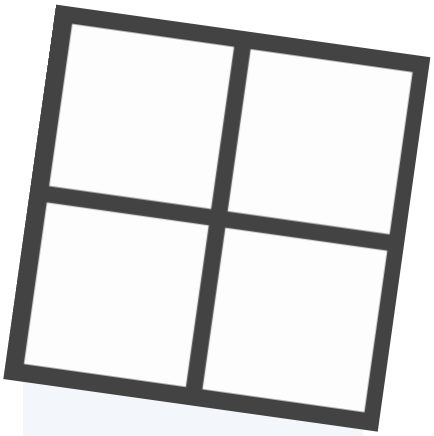

3 + 1 = ___

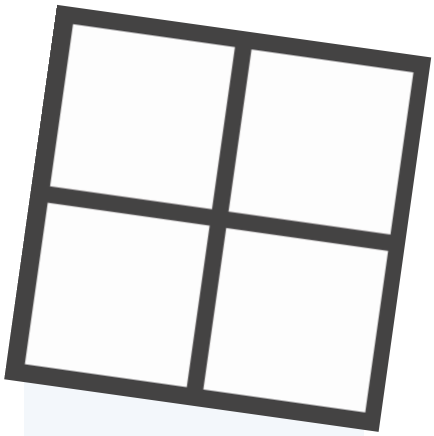

2 + 0 = ___

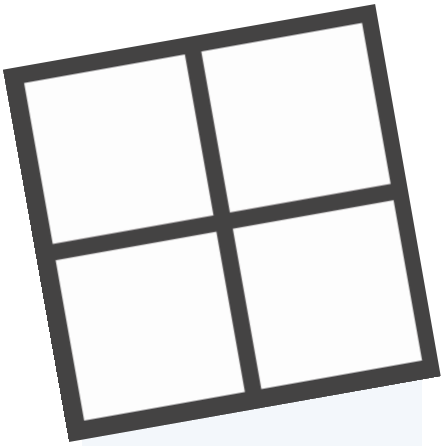

2 + 2 = ___

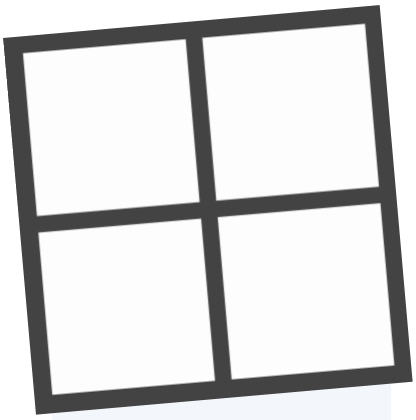

1 + 3 = ___

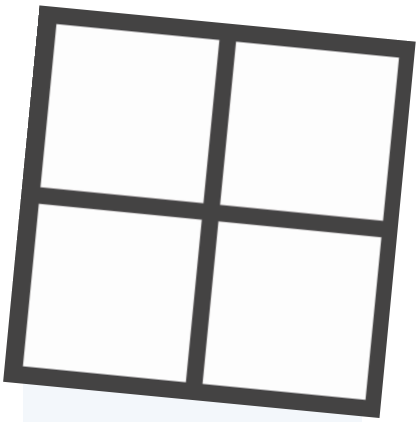

4 + 0 = ___

© A. Musan-Berning

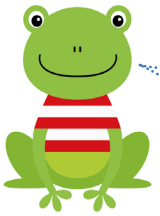

Lege mit Plättchen und sage die Aufgabe. Schreibe das Ergebnis auf.

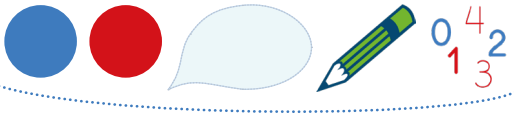

Name _____

Datum _____

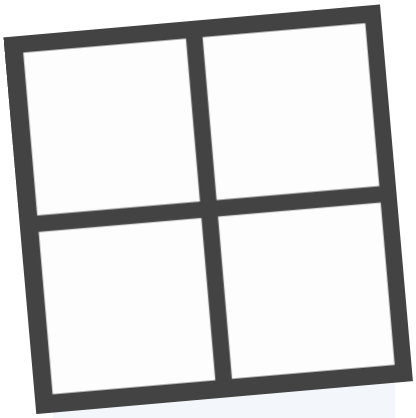

3 + 0 = ___

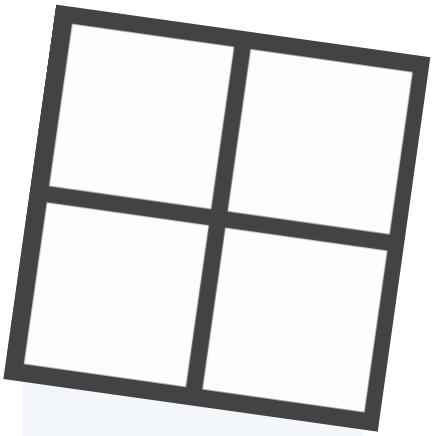

1 + 3 = ___

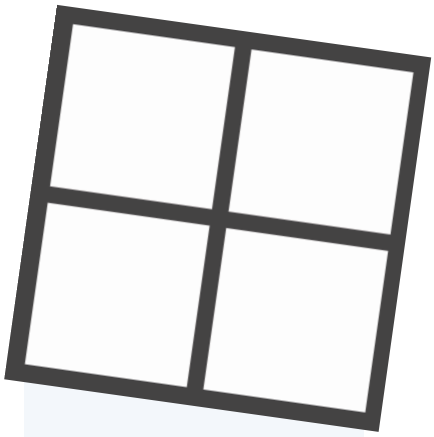

2 + 2 = ___

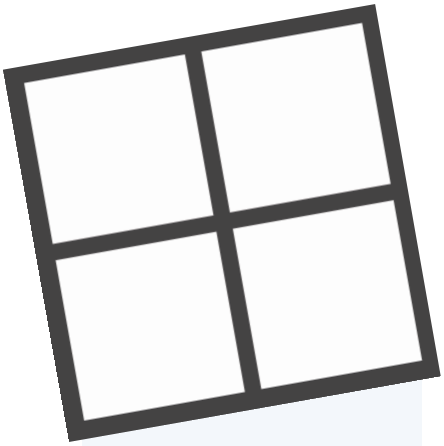

1 + 0 = ___

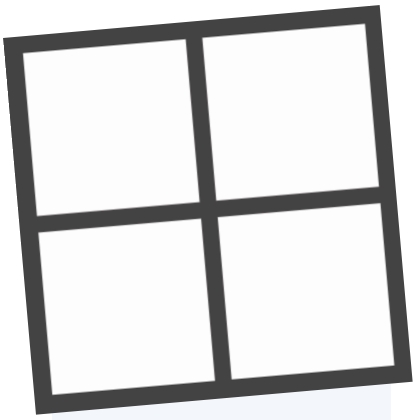

3 + 1 = ___

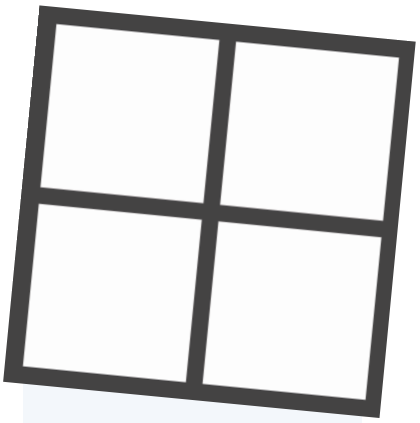

2 + 1 = ___

© A. Musan-Berning

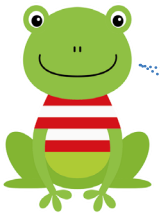

Male blaue und rote Punkte. Sage die Aufgabe und schreibe das Ergebnis auf.

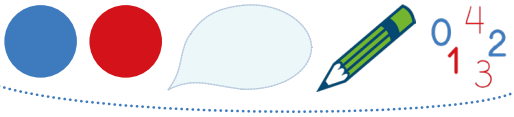

Name _____

Datum _____

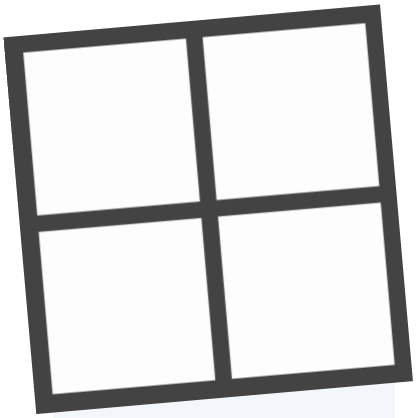

1 + 1 = ___

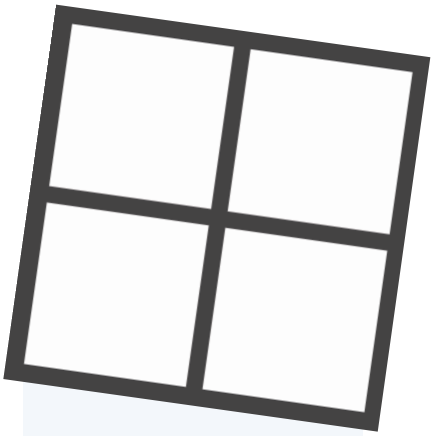

2 + 2 = ___

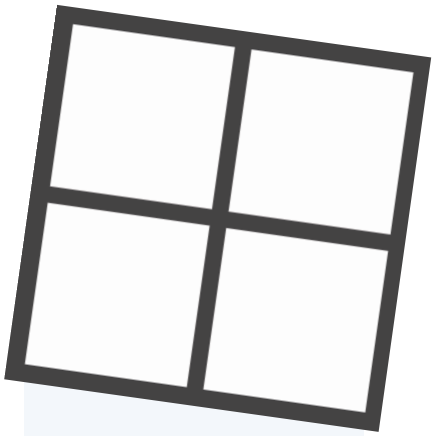

3 + 0 = ___

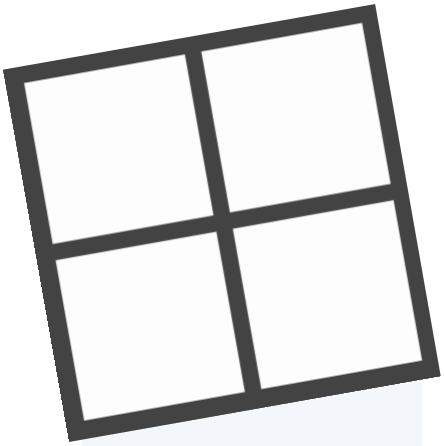

2 + 1 = ___

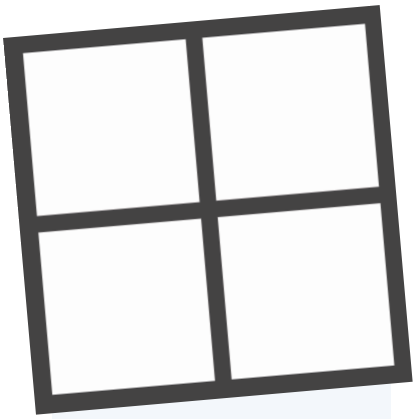

3 + 1 = ___

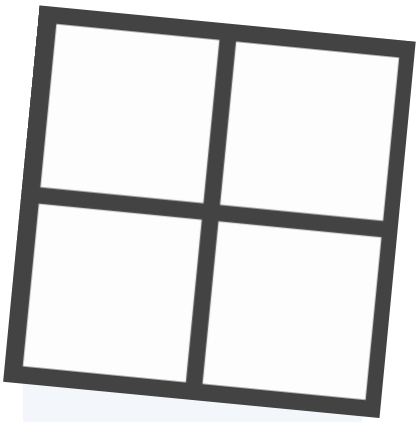

1 + 2 = ___

© A. Musan-Berning

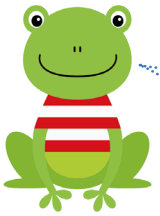

Male blaue und rote Punkte. Sage die Aufgabe und schreibe das Ergebnis auf.

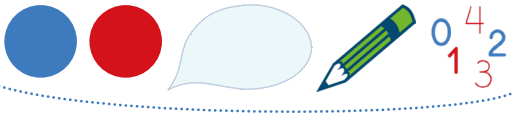

Name _____

Datum _____

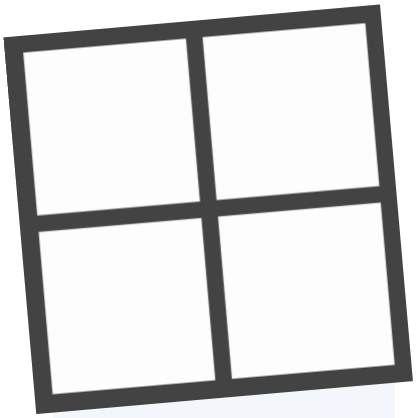

1 + 2 = ___

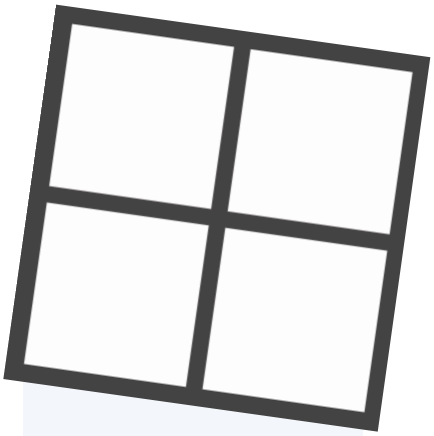

2 + 2 = ___

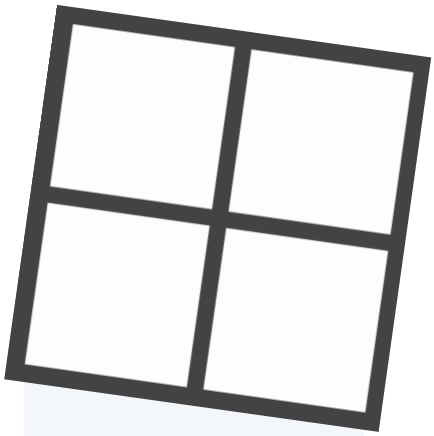

4 + 0 = ___

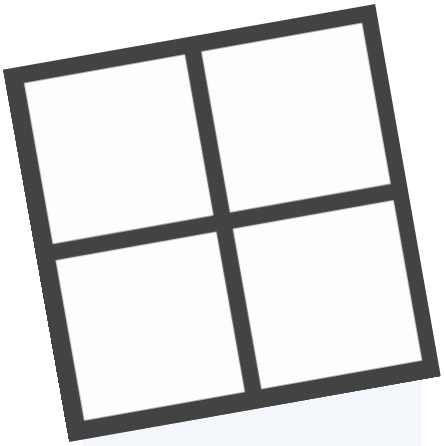

1 + 1 = ___

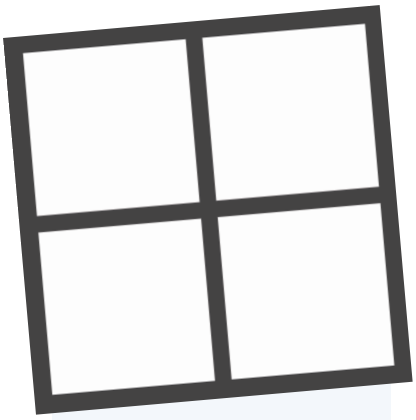

0 + 1 = ___

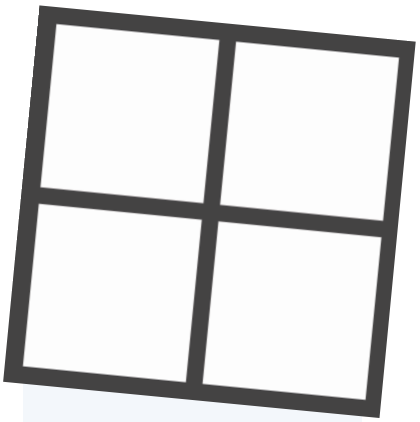

1 + 3 = ___

© A. Musan-Berning

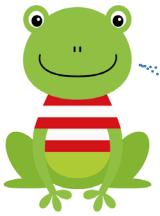

Male blaue und rote Punkte. Sage die Aufgabe und schreibe das Ergebnis auf.

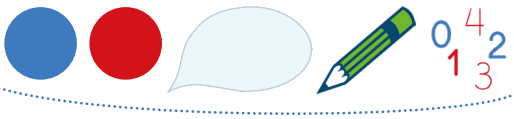

Name _____

Datum _____

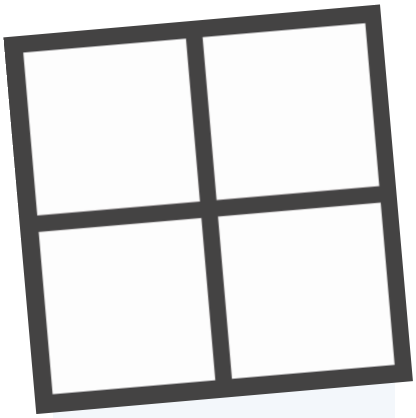

2 + 0 = ___

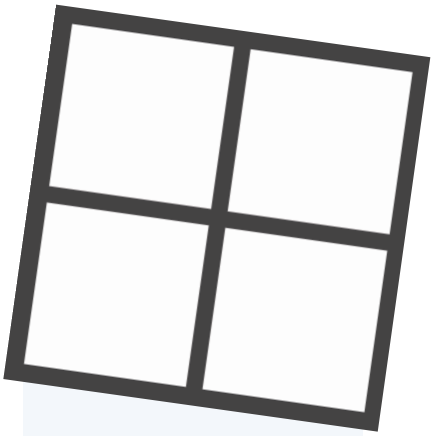

3 + 1 = ___

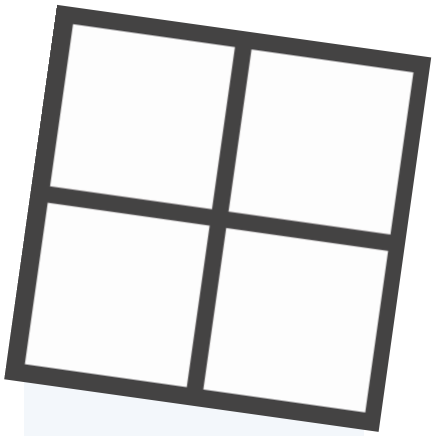

3 + 0 = ___

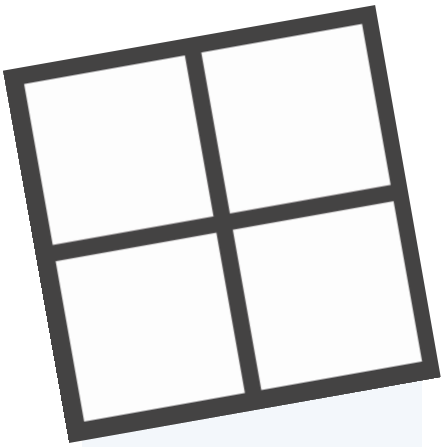

1 + 3 = ___

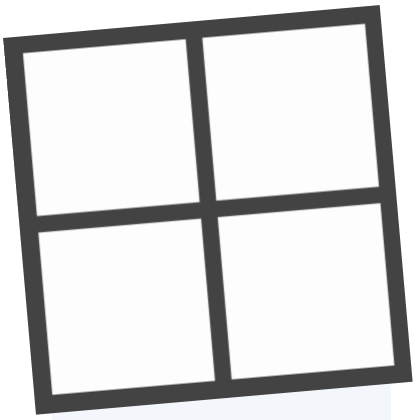

2 + 1 = ___

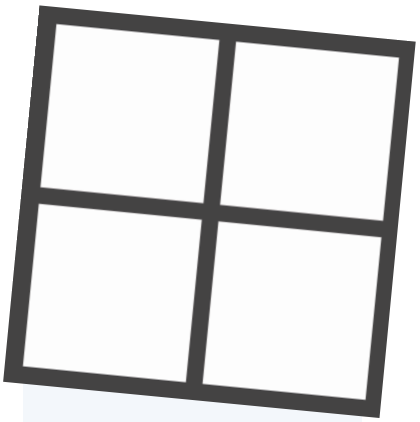

0 + 4 = ___

© A. Musan-Berning

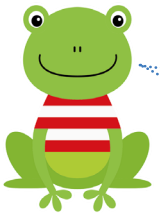

Schreibe die Aufgabe und das Ergebnis auf.

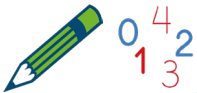

Name _____

Datum _____

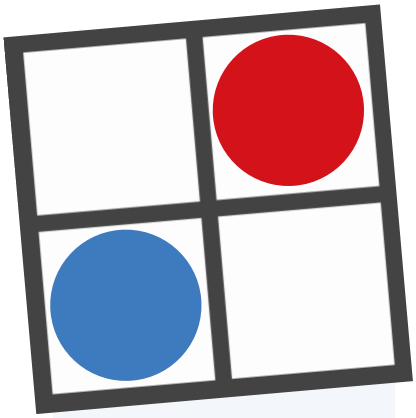

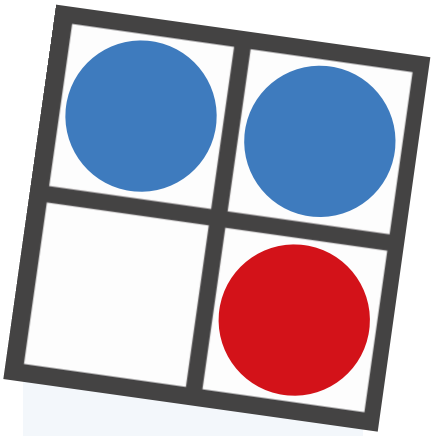

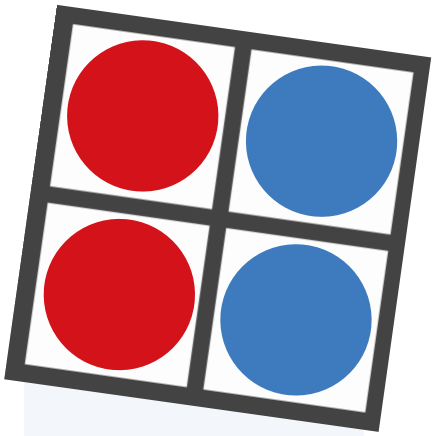

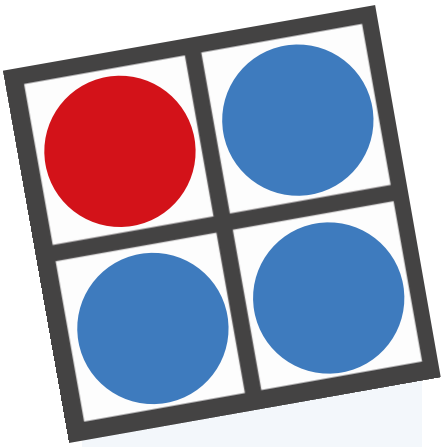

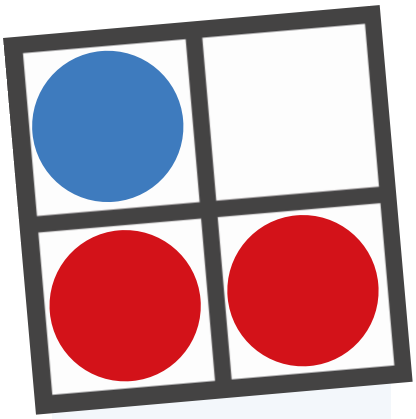

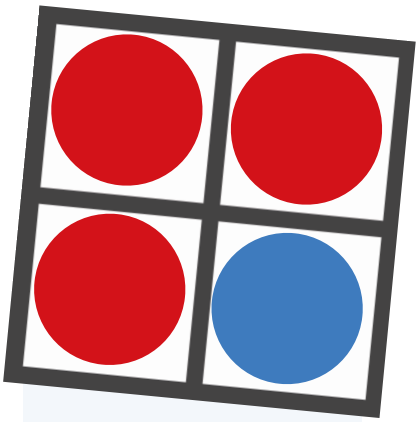

© A. Musan-Berning

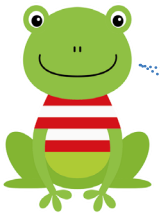

Schreibe die Aufgabe und das Ergebnis auf.

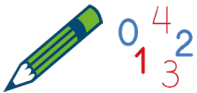

Name _____

Datum _____

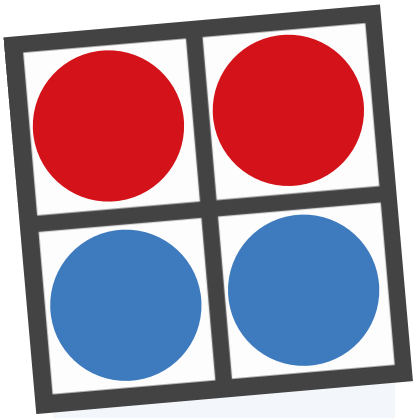

.....

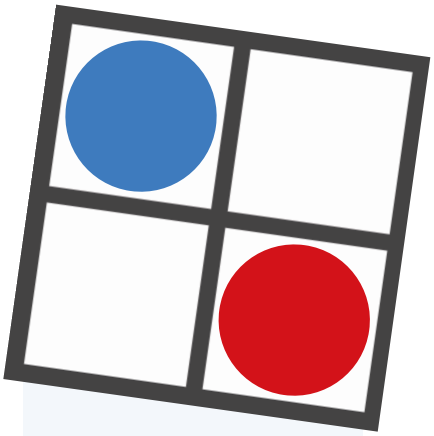

.....

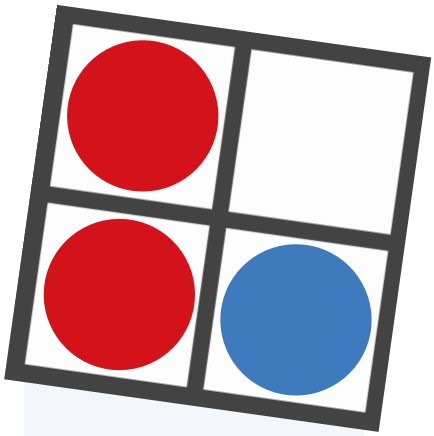

.....

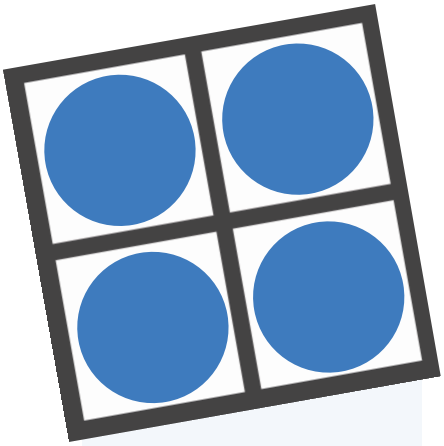

.....

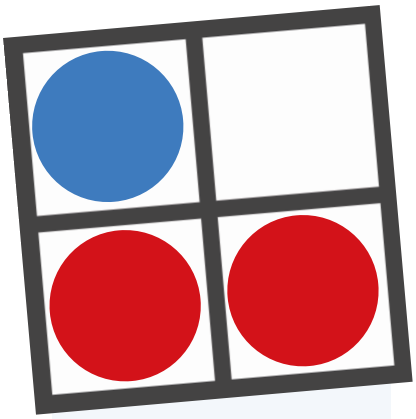

.....

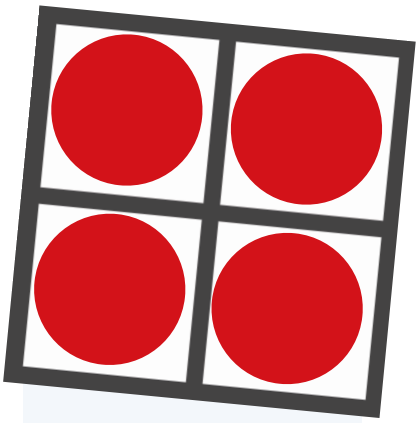

.....

© A. Musan-Berning

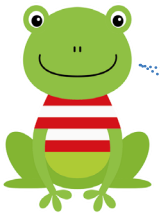

Schreibe die Aufgabe und das Ergebnis auf.

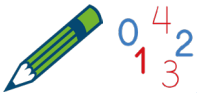

Name _____

Datum _____

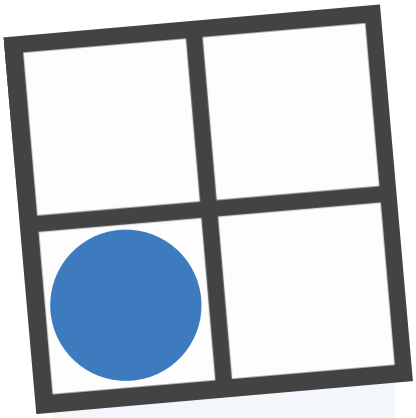

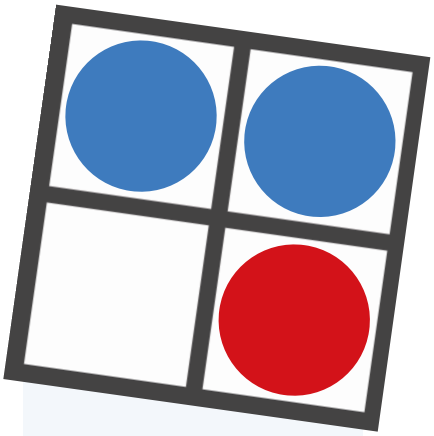

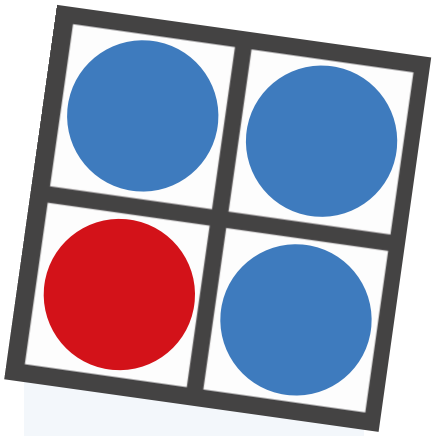

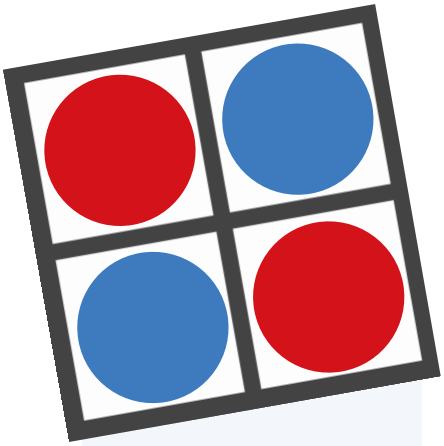

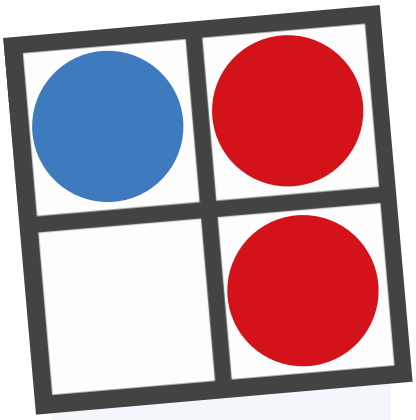

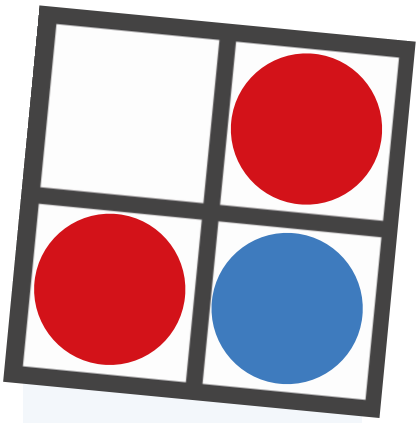

© A. Musan-Berning

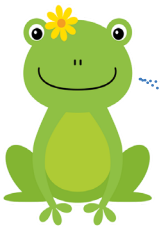

Lege mit Plättchen.

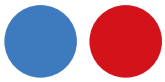

Name _____

Datum _____

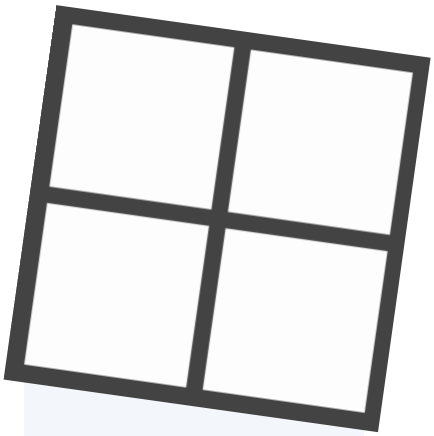

2 - 1

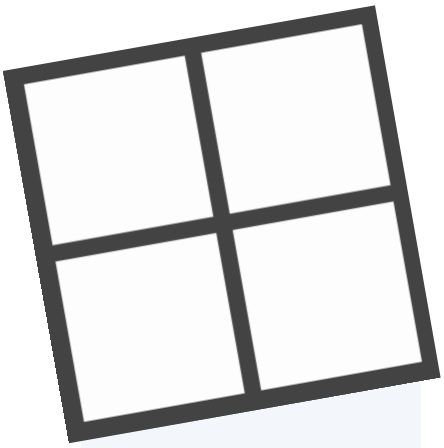

3 - 2

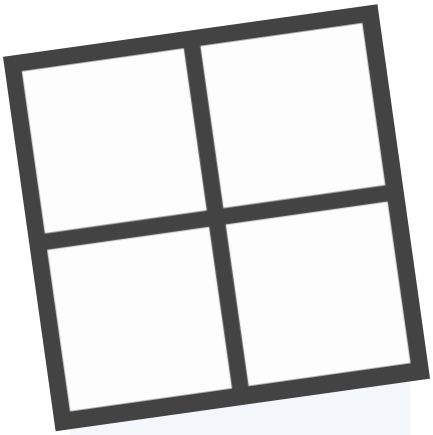

1 - 1

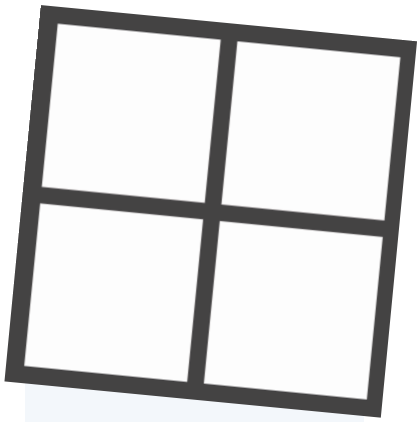

4 - 1

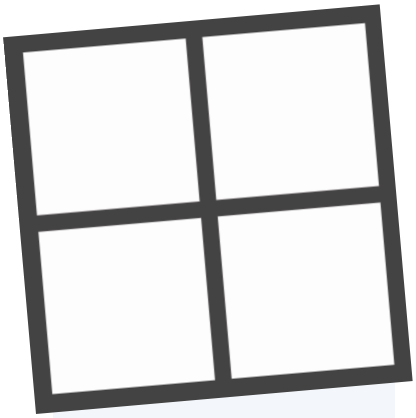

4 - 3

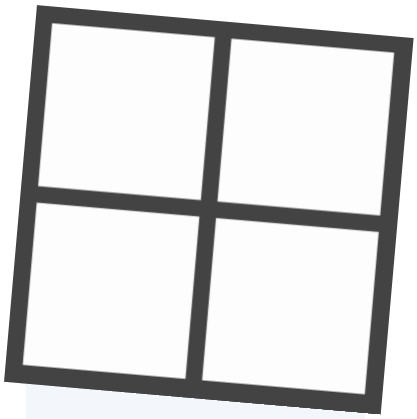

3 - 1

© A. Musan-Berning

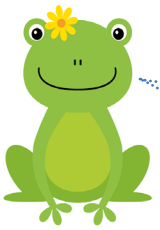

Lege mit Plättchen.

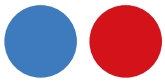

Name _____

Datum _____

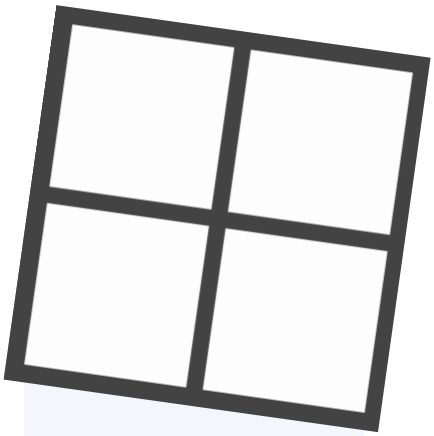

2-1

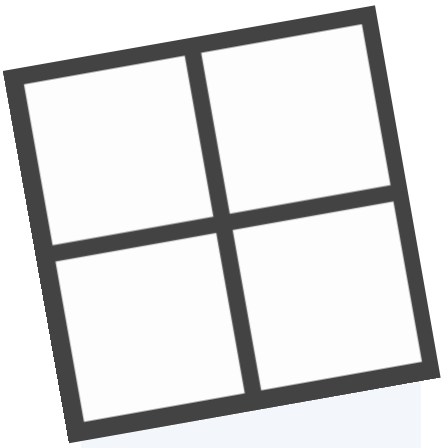

4-2

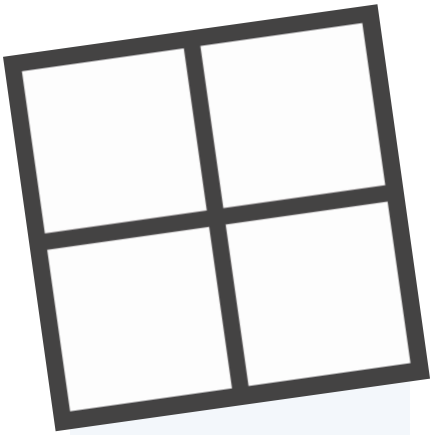

4-3

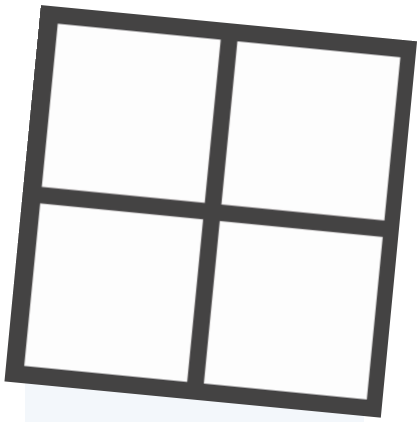

3-1

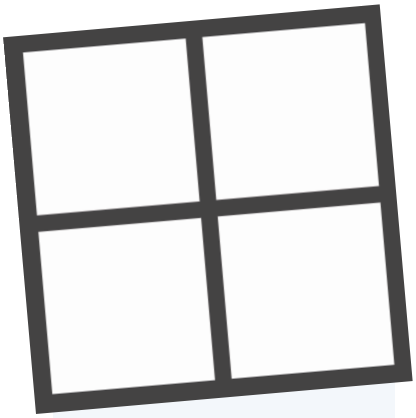

2-2

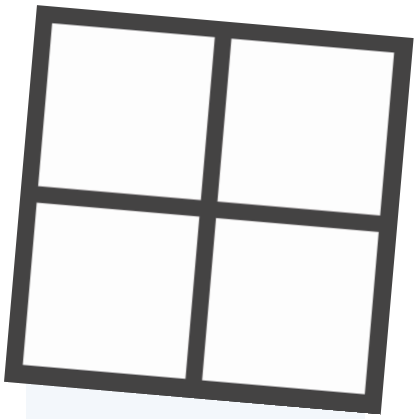

4-1

© A. Musan-Berning

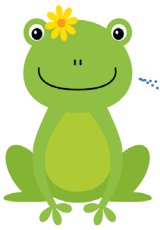

Lege mit Plättchen.

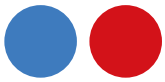

Name _____

Datum _____

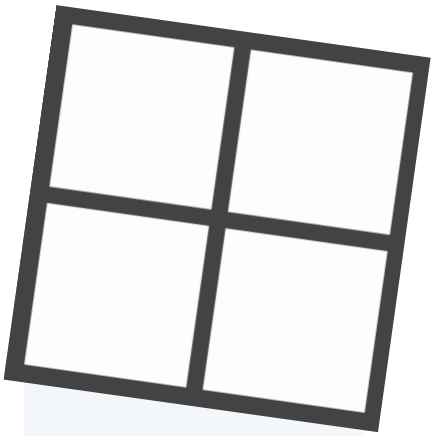

4 - 0

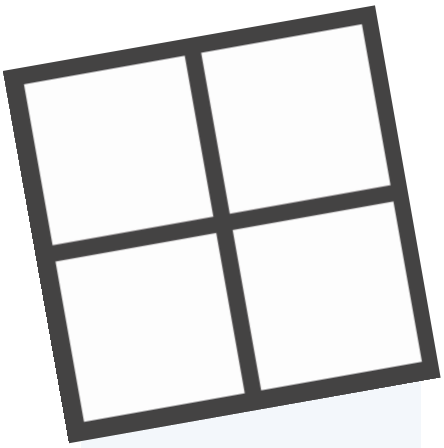

1 - 1

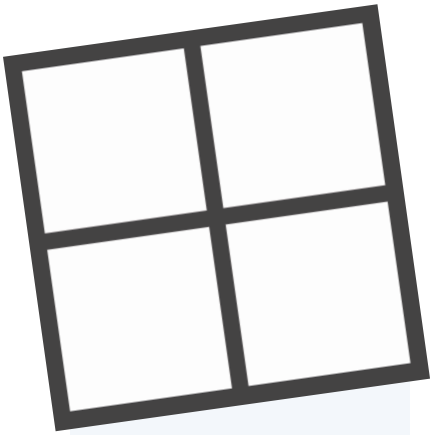

2 - 1

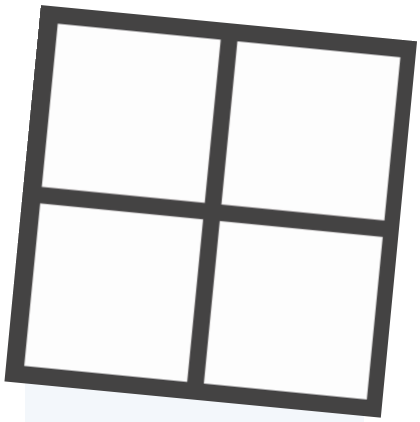

4 - 2

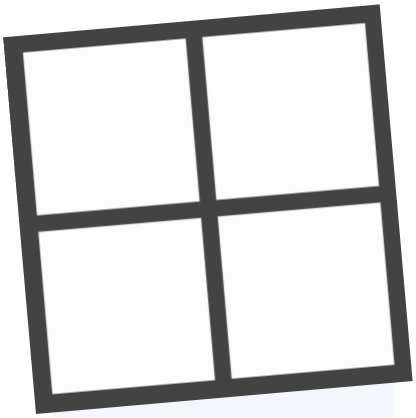

3 - 2

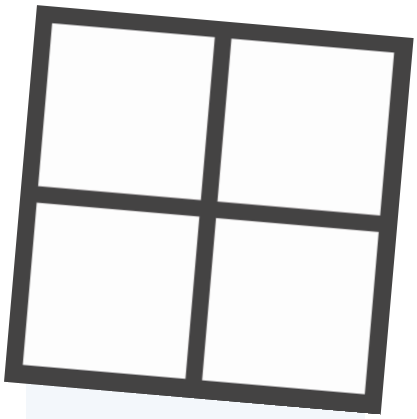

2 - 1

© A. Musan-Berning

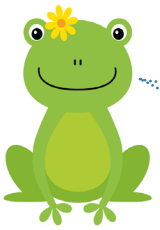

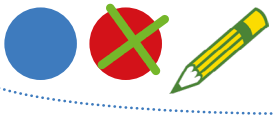

Male Punkte.
Streiche Punkte durch.

Name _____

Datum _____

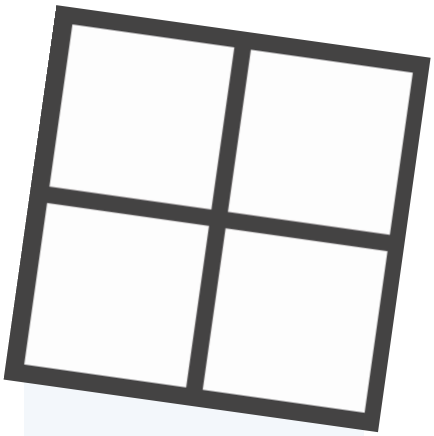

3 - 1

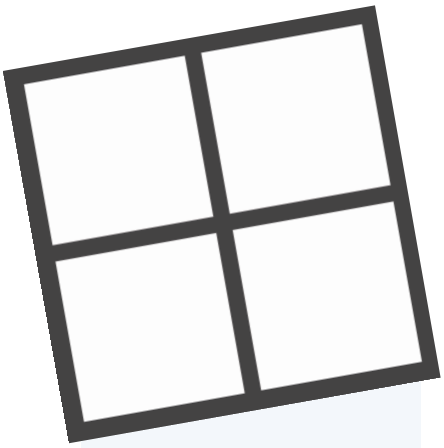

2 - 1

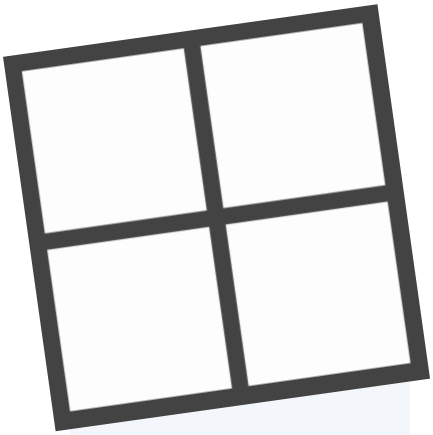

4 - 2

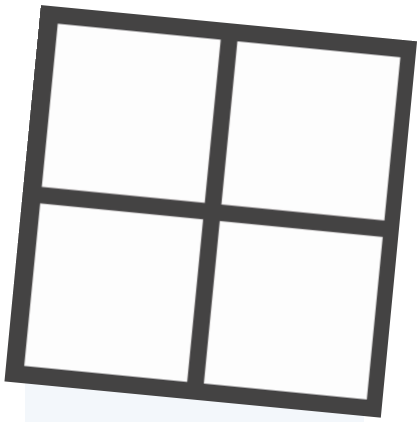

4 - 3

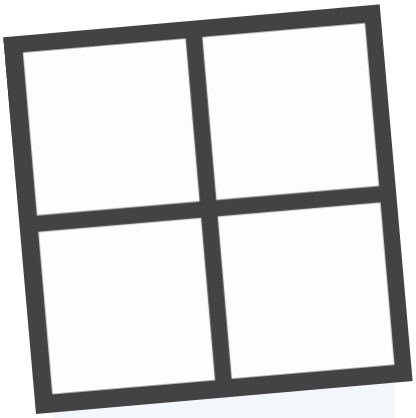

3 - 2

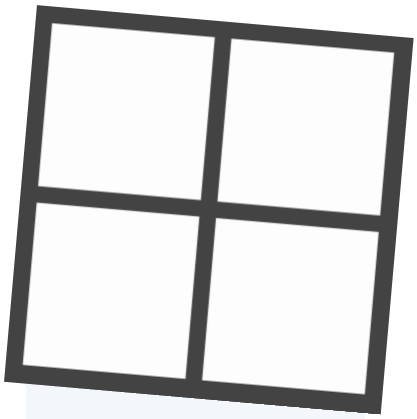

1 - 1

© A. Musan-Berning

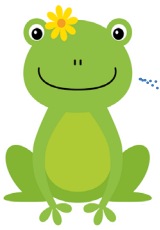

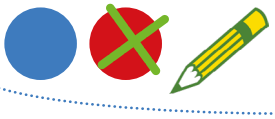

Male Punkte.
Streiche Punkte durch.

Name _____

Datum _____

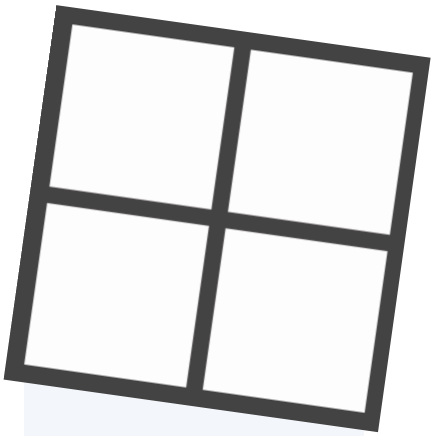

1-1

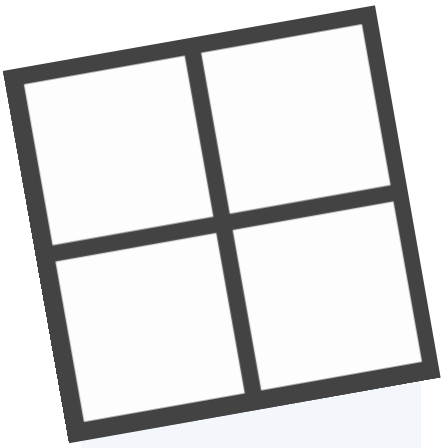

3-1

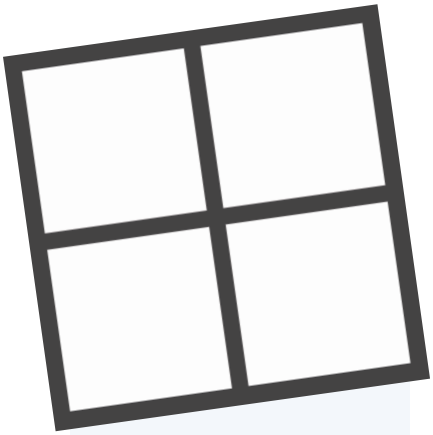

3-2

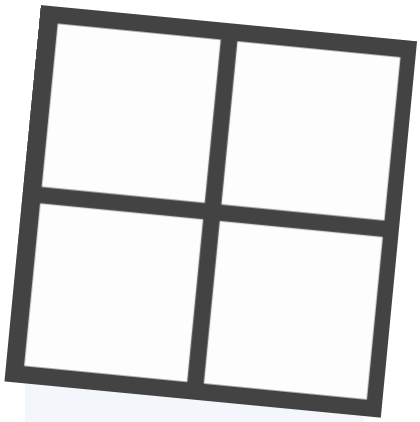

2-1

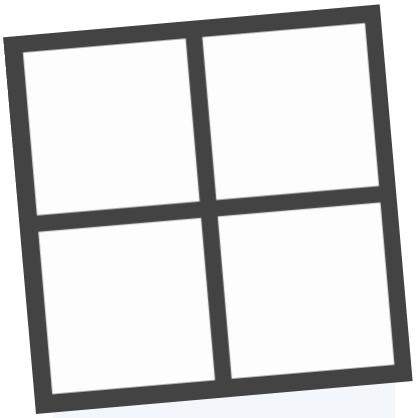

4-2

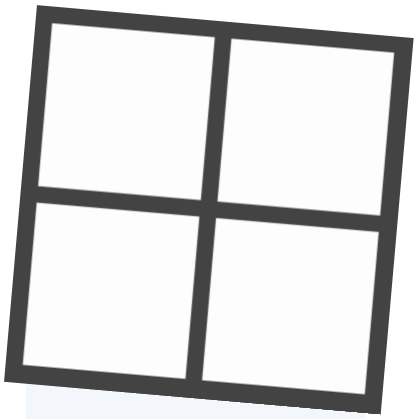

3-3

© A. Musan-Berning

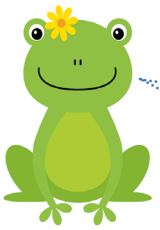

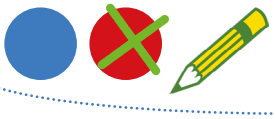

Male Punkte.
Streiche Punkte durch.

Name _____

Datum _____

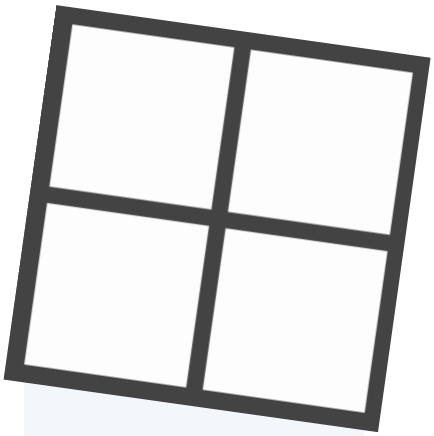

4 - 4

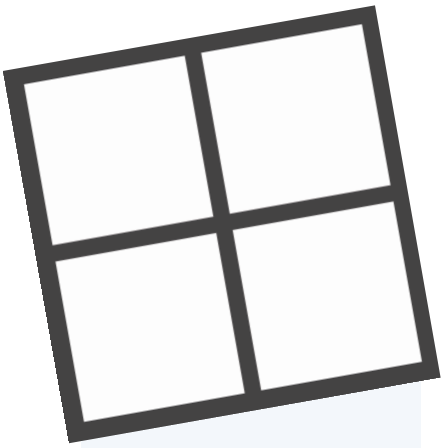

2 - 2

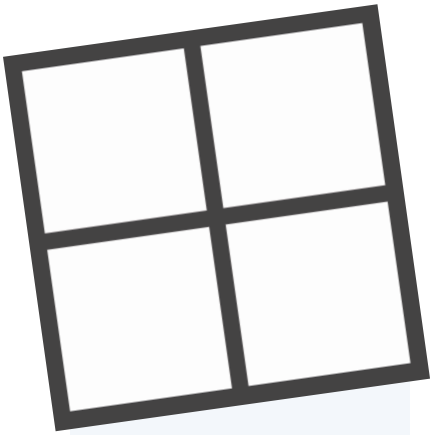

3 - 1

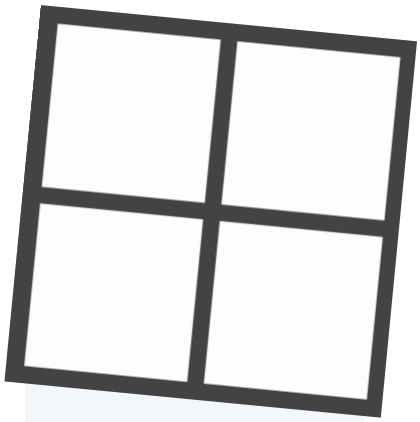

3 - 2

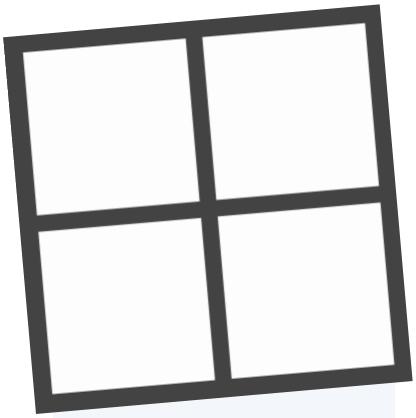

4 - 2

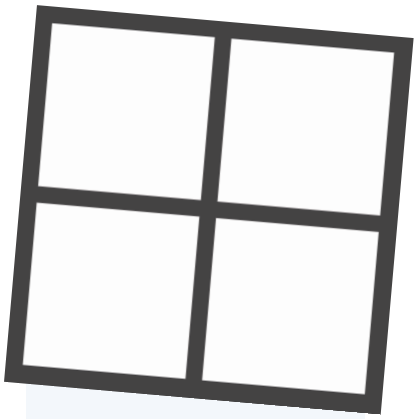

2 - 1

© A. Musan-Berning

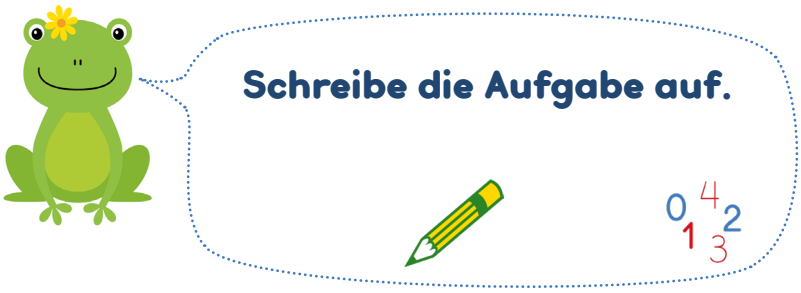

Name .....

Datum .....

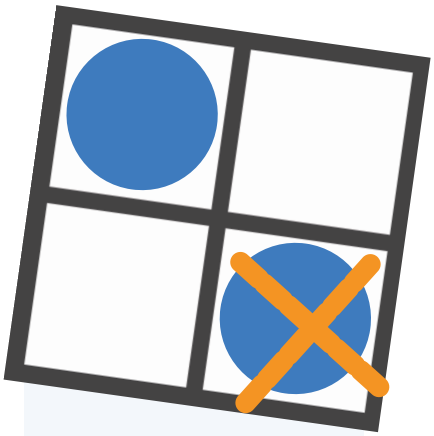

.....

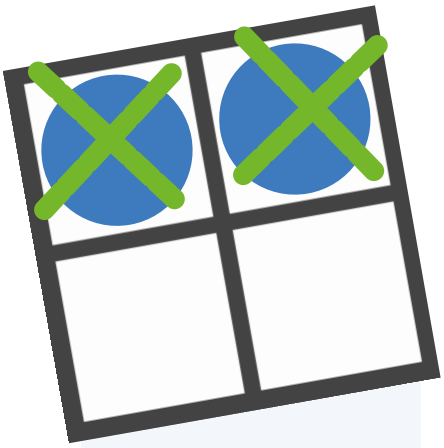

.....

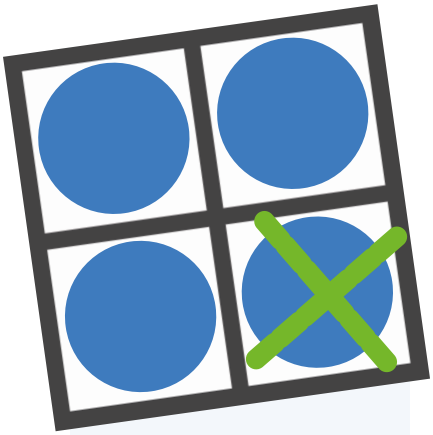

.....

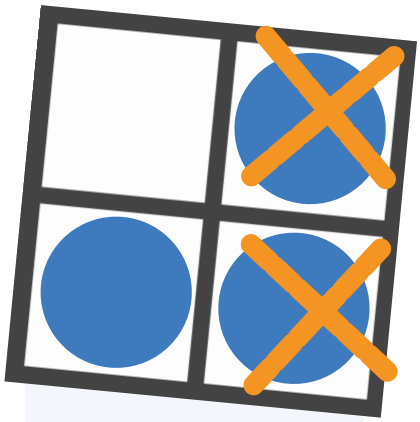

.....

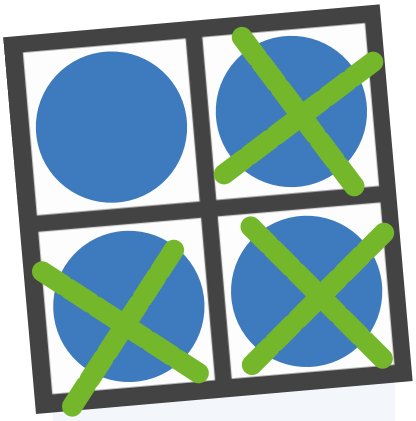

.....

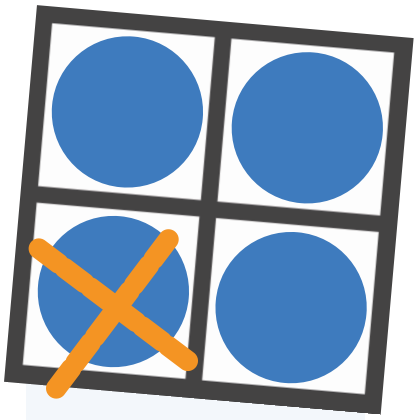

.....

© A. Musan-Berning

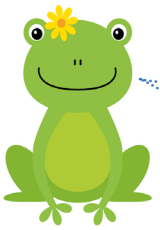

Schreibe die Aufgabe auf.

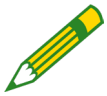

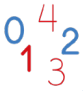

Name .....

Datum .....

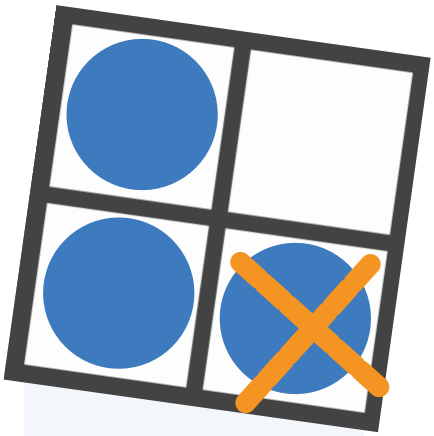

.....

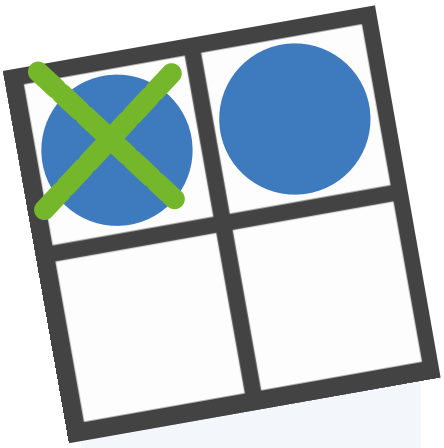

.....

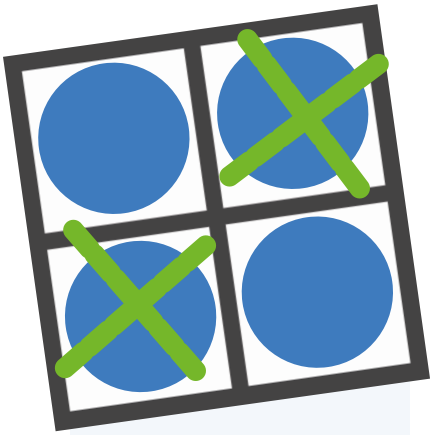

.....

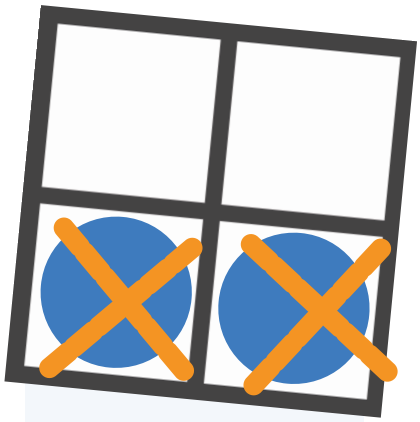

.....

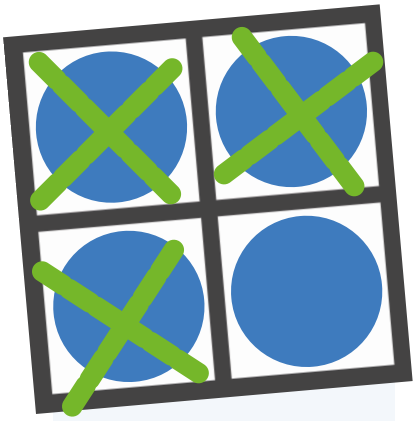

.....

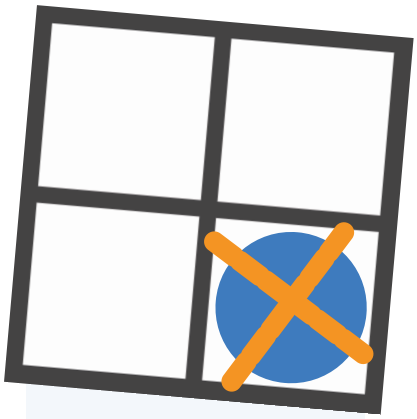

.....

© A. Musan-Berning

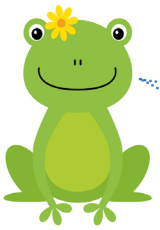

Schreibe die Aufgabe auf.

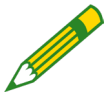

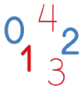

Name .....

Datum .....

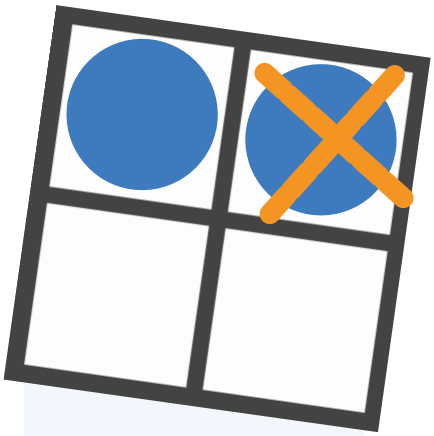

.....

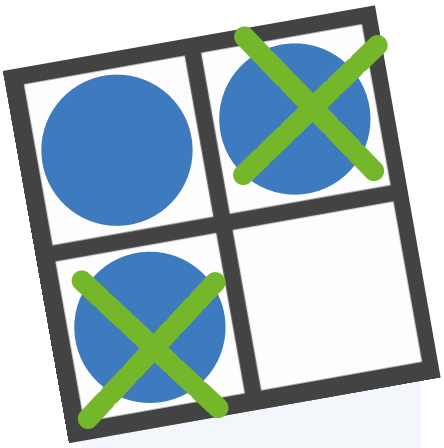

.....

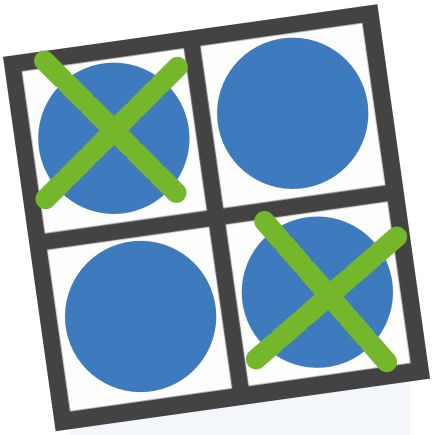

.....

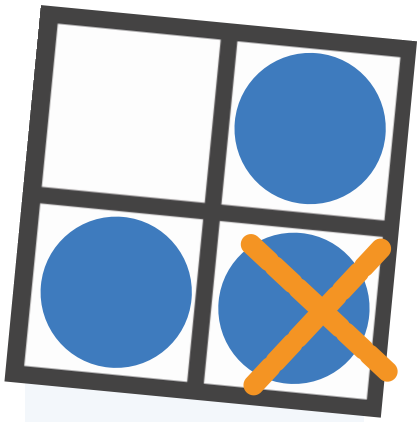

.....

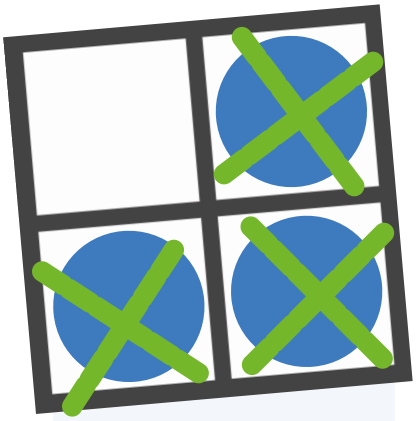

.....

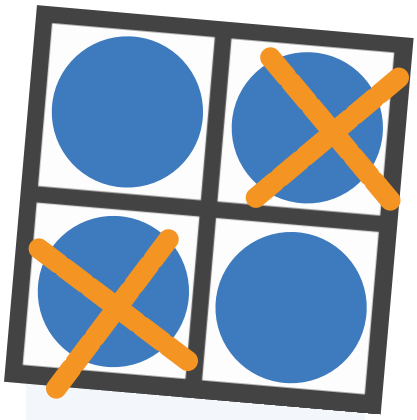

.....

© A. Musan-Berning

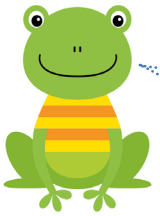

Lege und nimm Plättchen weg. Sage die Aufgabe und schreibe das Ergebnis auf.

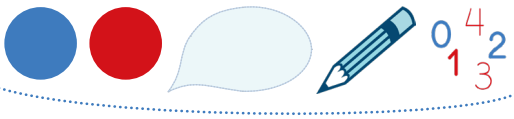

Name _____

Datum _____

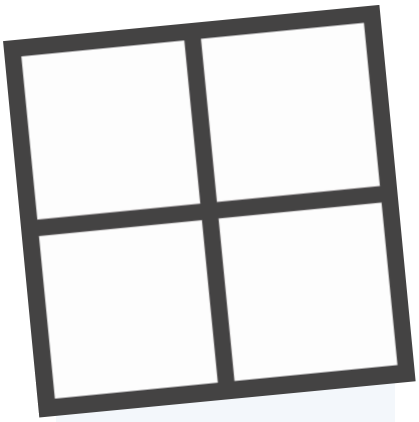

2-1= ___

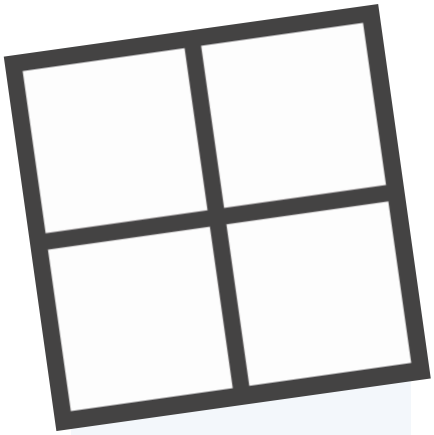

4-1= ___

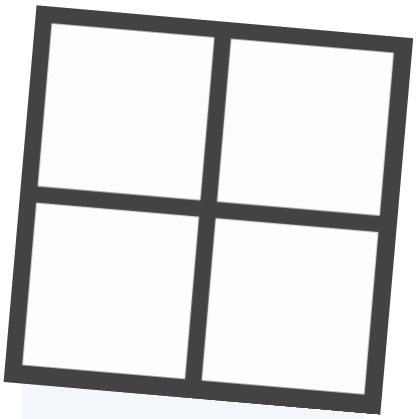

1-1= ___

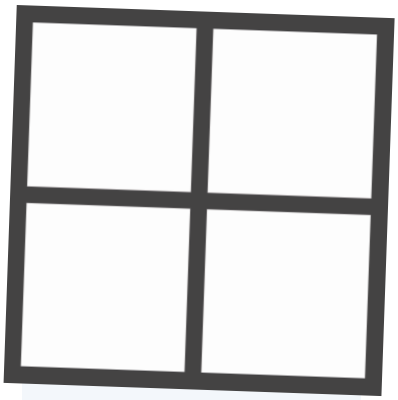

3-2= ___

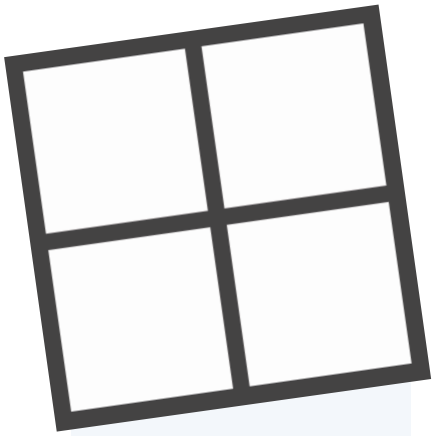

4-2= ___

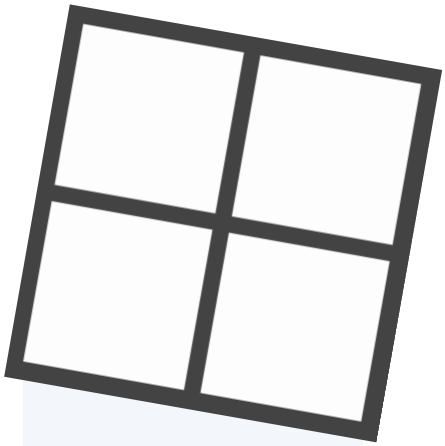

3-1= ___

© A. Musan-Berning

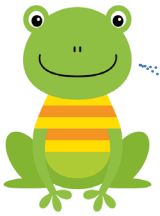

Lege und nimm Plättchen weg. Sage die Aufgabe und schreibe das Ergebnis auf.

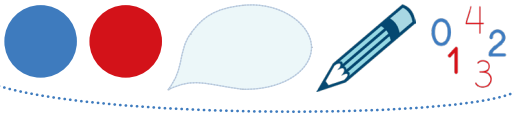

Name _____

Datum _____

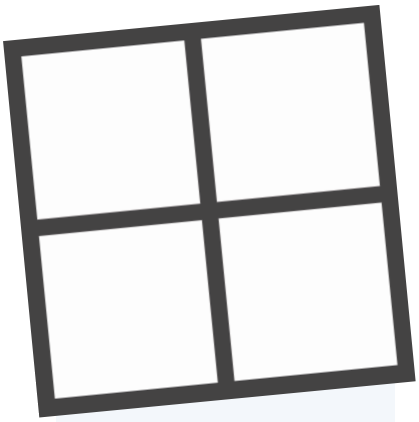

2-2=___

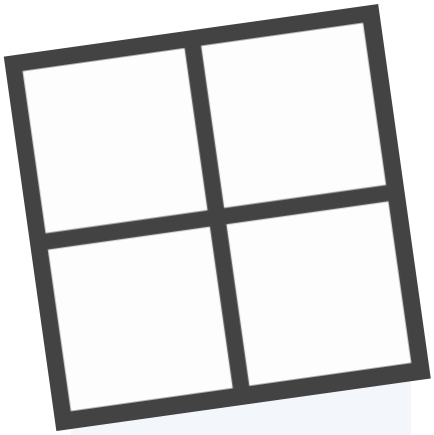

2-1=___

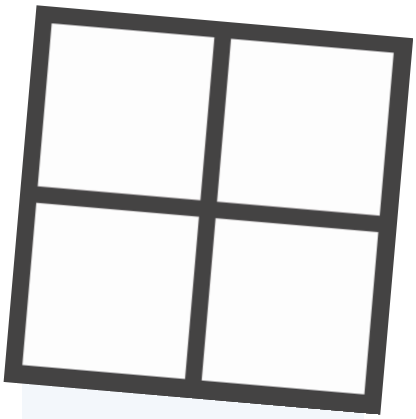

4-3=___

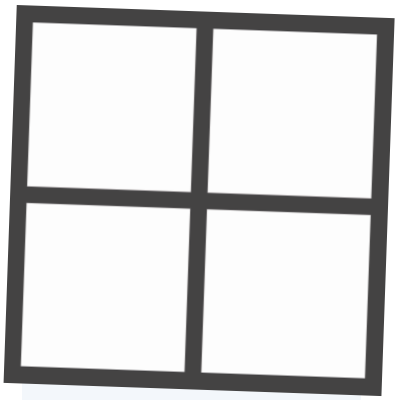

4-2=___

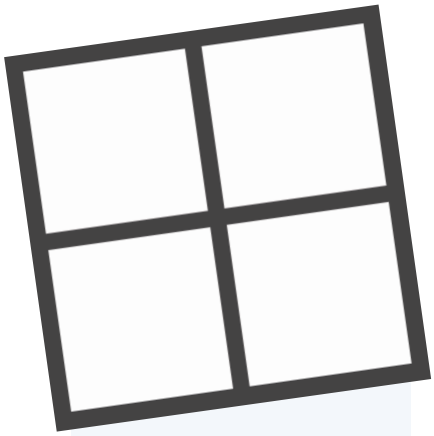

3-3=___

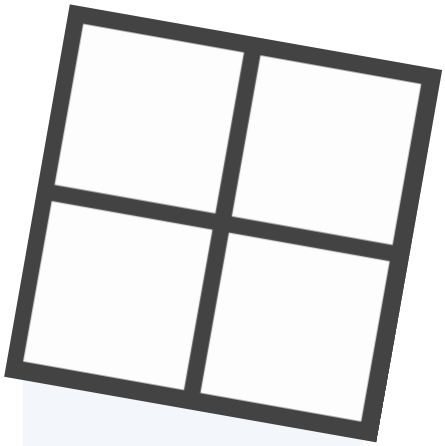

4-1=___

© A. Musan-Berning

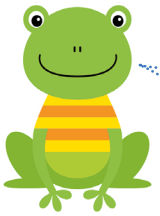

Lege und nimm Plättchen weg. Sage die Aufgabe und schreibe das Ergebnis auf.

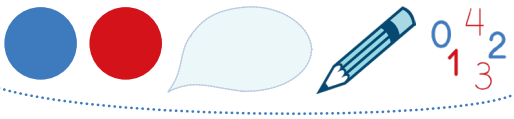

Name _____

Datum _____

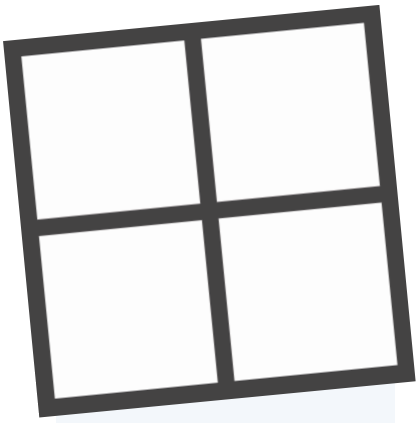

3-1= ___

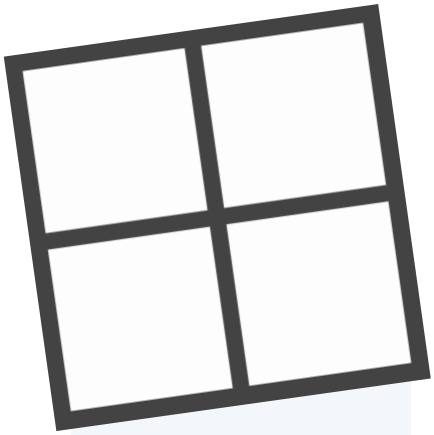

1-1= ___

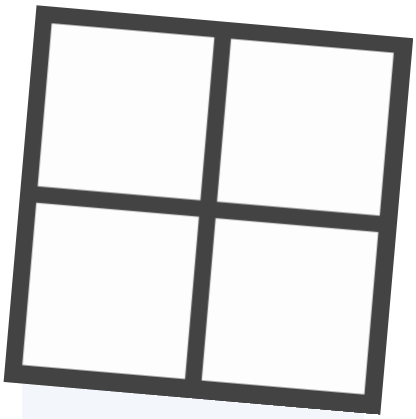

4-1= ___

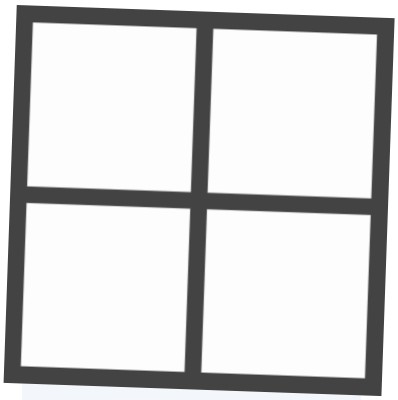

2-1= ___

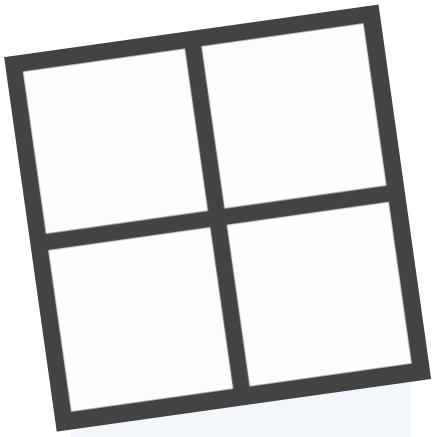

3-2= ___

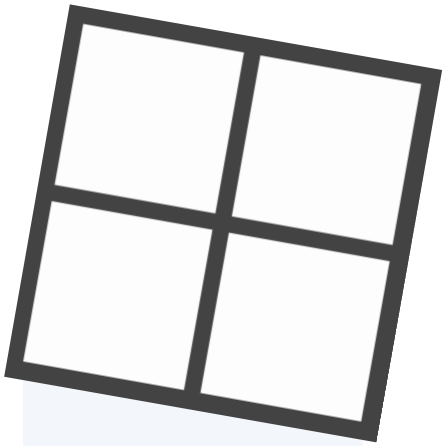

4-2= ___

© A. Musan-Berning

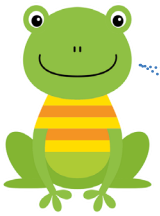

Male Punkte. Streiche Punkte. Sage die Aufgabe und schreibe das Ergebnis auf.

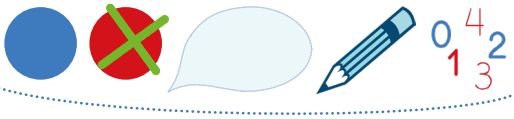

Name _____

Datum _____

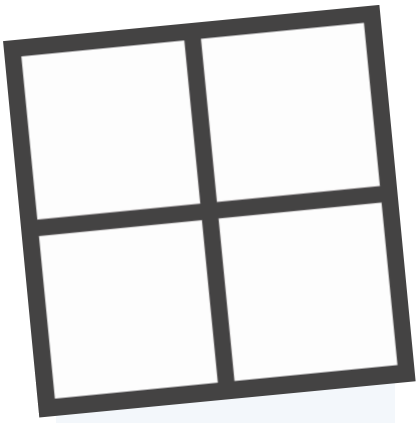

3 - 1 = ___

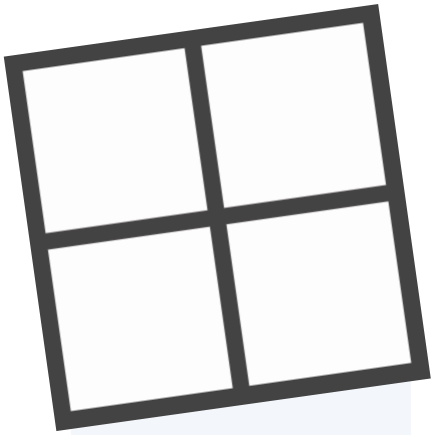

2 - 1 = ___

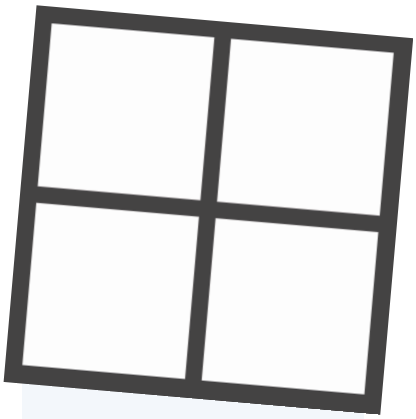

3 - 2 = ___

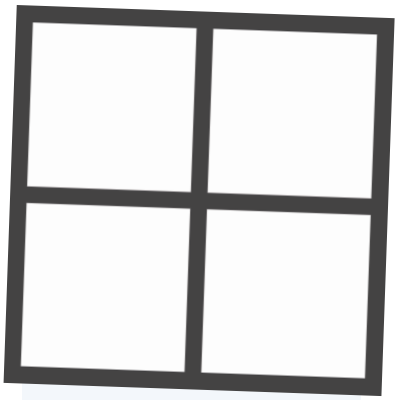

4 - 3 = ___

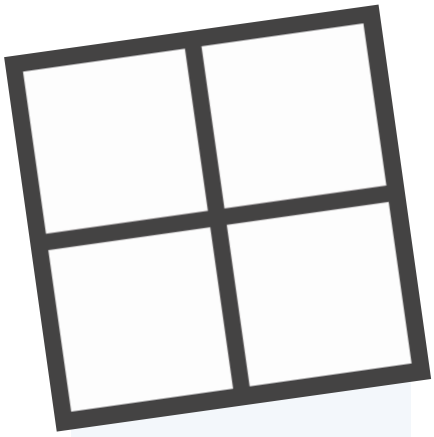

3 - 2 = ___

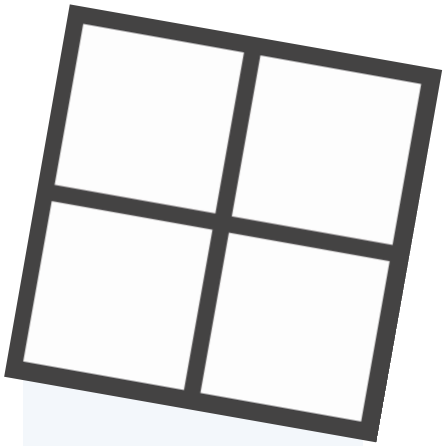

1 - 1 = ___

© A. Musan-Berning

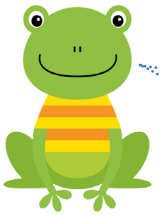

Male Punkte. Streiche Punkte. Sage die Aufgabe und schreibe das Ergebnis auf.

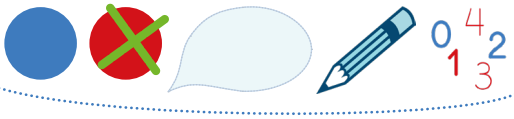

Name _____

Datum _____

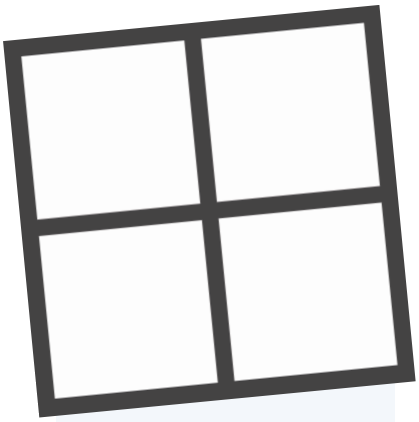

3-1= ___

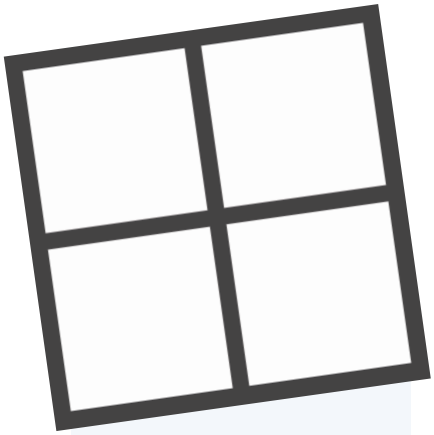

1-1= ___

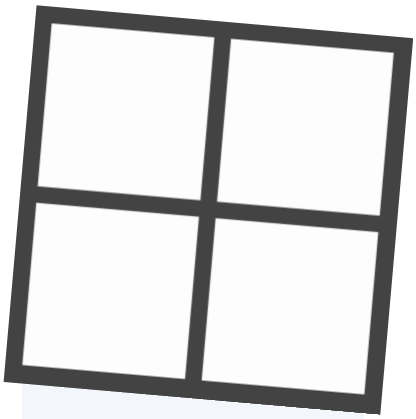

2-2= ___

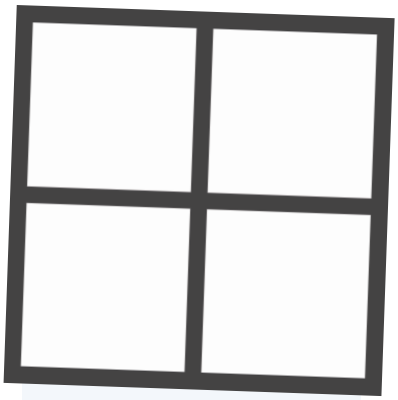

2-1= ___

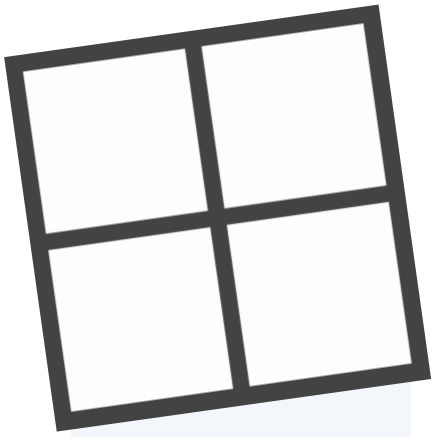

4-2= ___

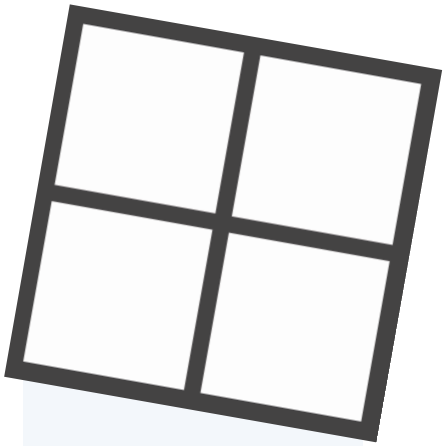

3-2= ___

© A. Musan-Berning

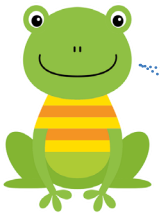

Male Punkte. Streiche Punkte. Sage die Aufgabe und schreibe das Ergebnis auf.

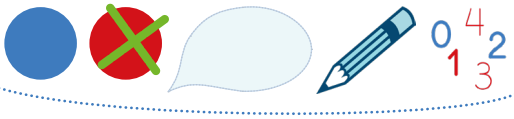

Name _____

Datum _____

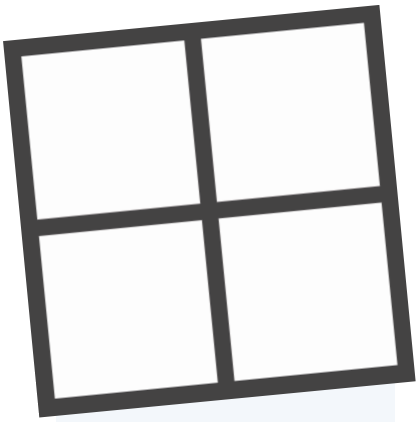

2-1= ___

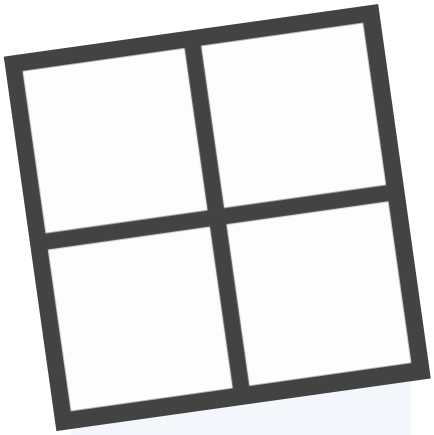

4-1= ___

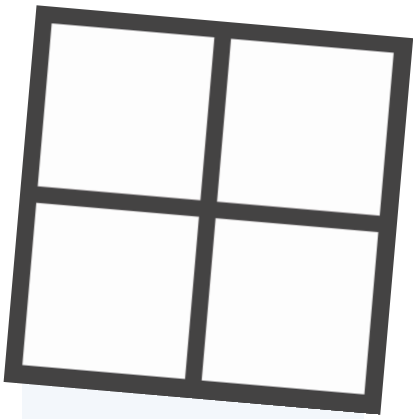

3-3= ___

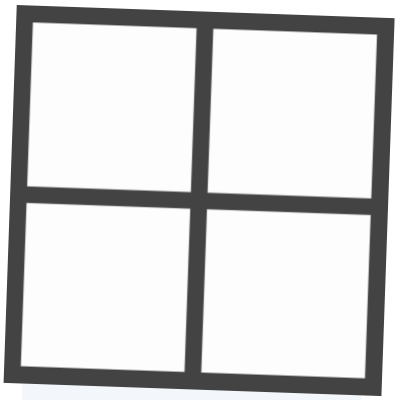

2-2= ___

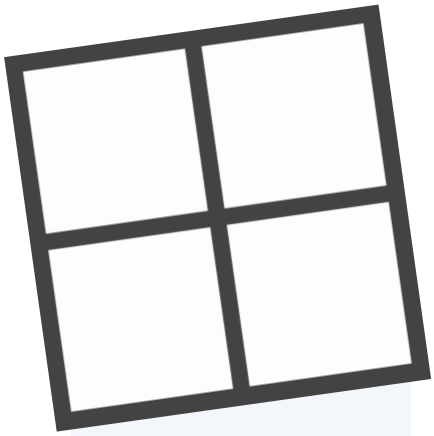

1-1= ___

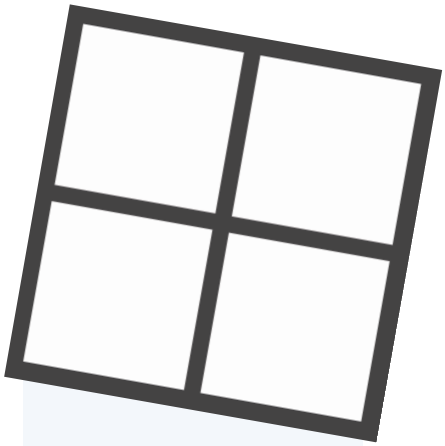

4-2= ___

© A. Musan-Berning

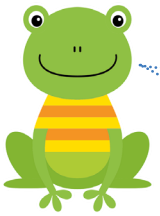

Schreibe die Aufgabe und das Ergebnis auf.

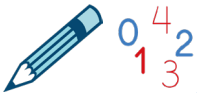

Name .....

Datum .....

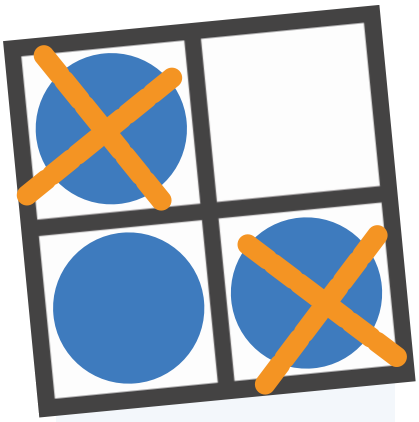

.....

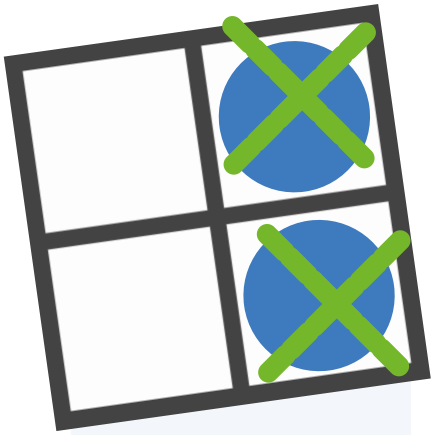

.....

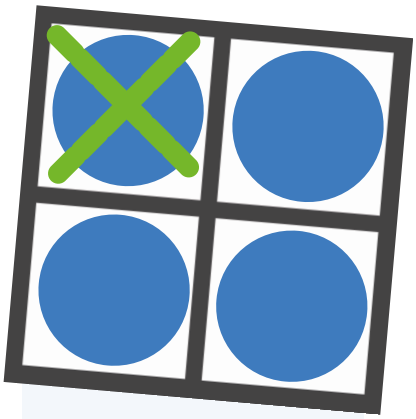

.....

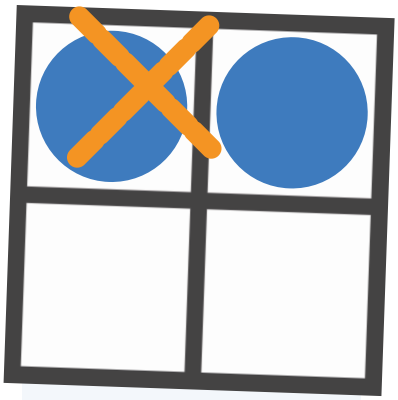

.....

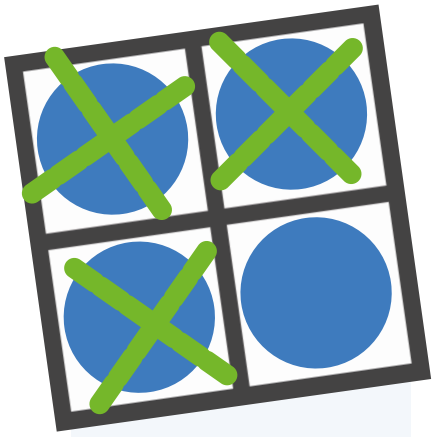

.....

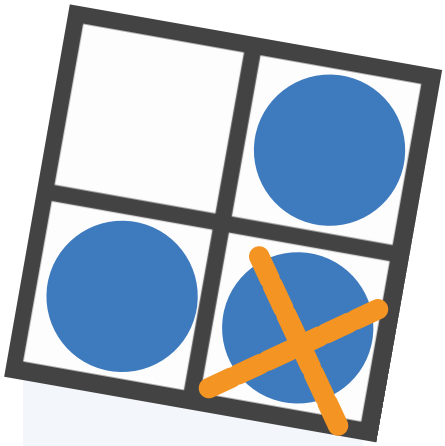

.....

© A. Musan-Berning

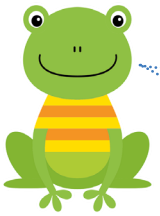

Schreibe die Aufgabe und das Ergebnis auf.

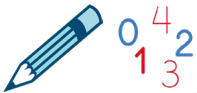

Name _____

Datum _____

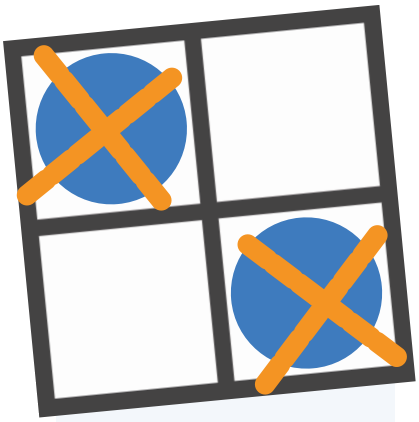

_____

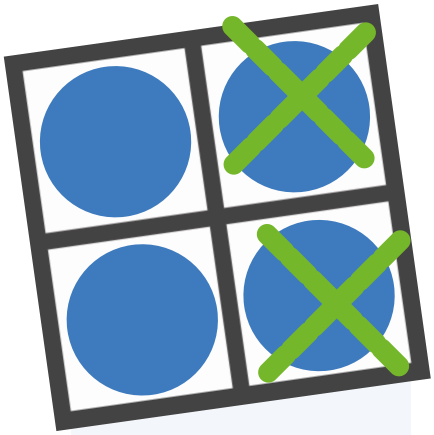

_____

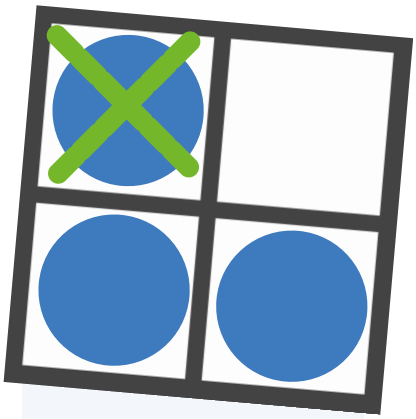

_____

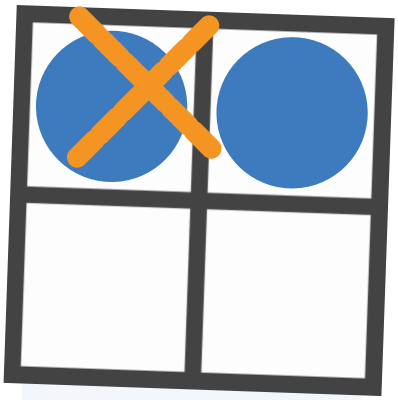

_____

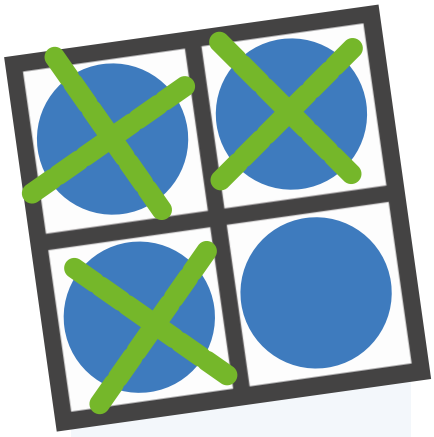

_____

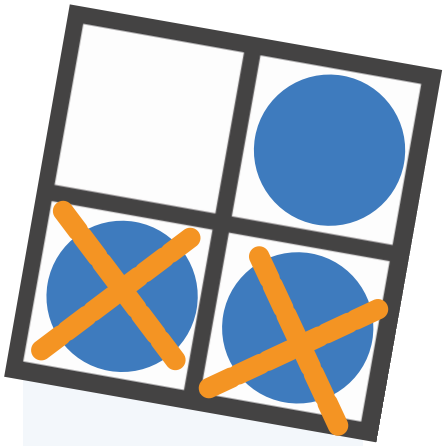

_____

© A. Musan-Berning

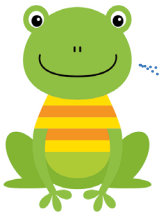

Schreibe die Aufgabe und das Ergebnis auf.

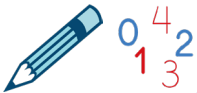

Name .....

Datum .....

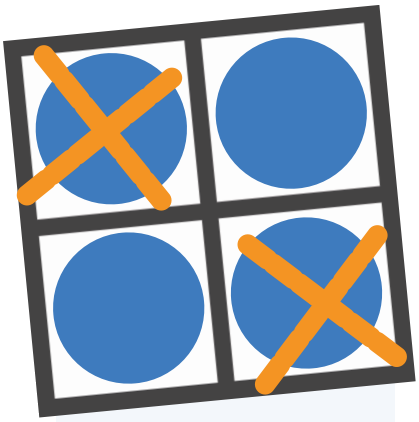

.....

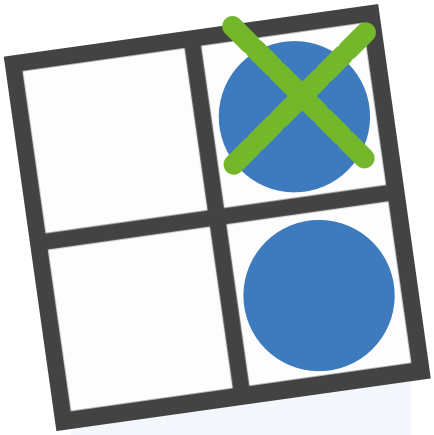

.....

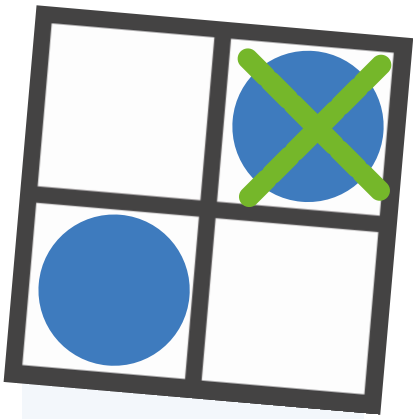

.....

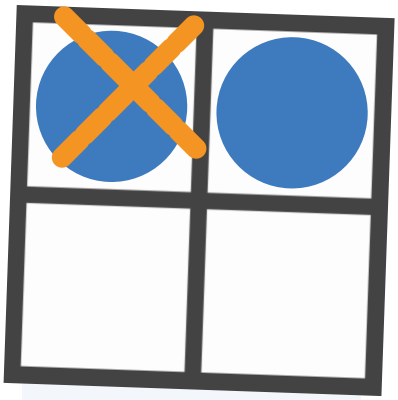

.....

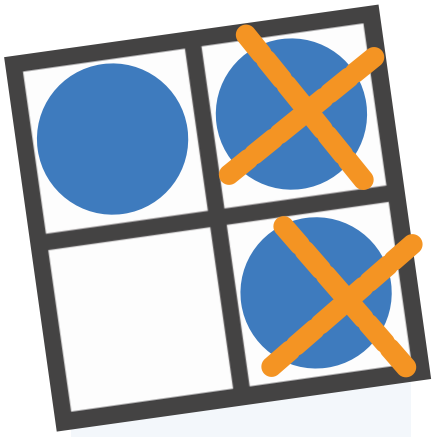

.....

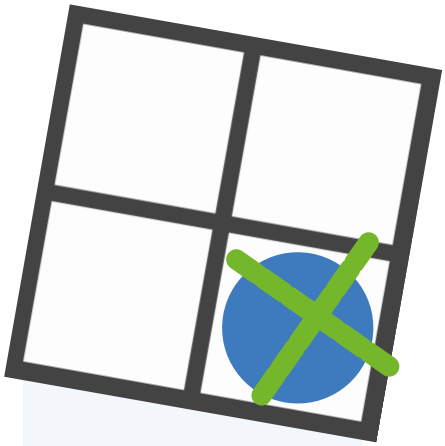

.....

© A. Musan-Berning